Math Practice Puzzles

Fractions and Decimals

by
Bob Olenych

SCHOLASTIC
PROFESSIONAL BOOKS
New York • Toronto • London • Auckland • Sydney
Mexico City • New Delhi • Hong Kong • Buenos Aires

Math Practice Puzzles: Fractions and Decimals © Bob Olenych, Scholastic Teaching Resources

DEDICATION
To Paula with all my love.

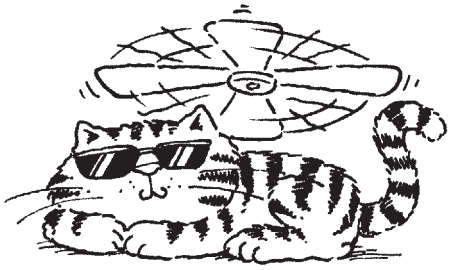

Scholastic Inc. grants teachers permission to photocopy the designated reproducible pages from this book for classroom use. No other part of this publication may be reproduced in whole or in part, or stored in a retrieval system, or transmitted in any form or by any means, electronic, mechanical, photocopying, recording, or otherwise, without written permission of the publisher. For information regarding permission, write to Scholastic Inc., 555 Broadway, New York, NY 10012.

Cover design by Kelli Thompson
Cover art by Mike Moran
Interior design by Melinda Belter
Interior illustrations by Steve Cox

ISBN 0-439-28850-9

Copyright © 2001 by Bob Olenych. All rights reserved.
Printed in the U.S.A.

Table of Contents

INTRODUCTION 4

FRACTIONS

Student Reference Pages 5
Quick Tips About Fractions

Equivalent Fractions
Break the Code 7
Equivalent Fraction Match 8
Equal Values 9

Comparing and Ordering Fractions
Greater Than 10
Least to Greatest 11

LCD and Lowest Terms
What Did the Ocean Say to the Seashore? 12
Find the Match 13

Addition and Subtraction
(like denominators)
Did You Hear? Riddles 14
Sticky Code 15
Mixed Number Search 16

Addition and Subtraction
(unlike denominators)
Why Couldn't the Great Houdini Ever Answer the Phone? 17
Low-Grade Infection 18
Humpty Dumpty Riddle 19
What's His Reason? 20
Let's Fly South 21

Multiplication and Division
39 Errors 22
Cross Them Out 23
Gone Fishing 24
Tic-Tac-Toe #1 25

DECIMALS

Student Reference Pages 26
Quick Tips About Decimals

Addition
Surfer Boy 28
Crack the Code #1 29

Subtraction
Let's Play Bingo 30
What's the Difference? 31

Mixed Practice *(addition and subtraction)*
Shapely Math 32
Equal Values 33

Multiplication
Cross-Number Puzzle 34
Question and Answer 35
Last Number—First Number 36
Crack the Code #2 37

Division
Tic-Tac-Toe #2 38
Division Bingo 39

Mixed Practice *(addition, subtraction, multiplication, and division)*
Decimal Fun 40
Follow the Arrows 41
Baseball Trivia 42

Fractions and Decimals
Decimal Match 43
Match It 44
Super Challenge 45

ANSWER KEY 46

Math Practice Puzzles: Fractions and Decimals © Bob Olenych, Scholastic Teaching Resources

Introduction

WORKING WITH FRACTIONS AND DECIMALS CAN BE FUN!

When students grasp how fractions and decimals appear in their everyday lives—from dividing a chocolate bar into equal servings to producing change from a money transaction—they are ready to work with these concepts in more advanced ways. I build on each new understanding and follow up with engaging, self-checking practice exercises like the ones in this book.

WHAT YOU'LL FIND IN THIS BOOK

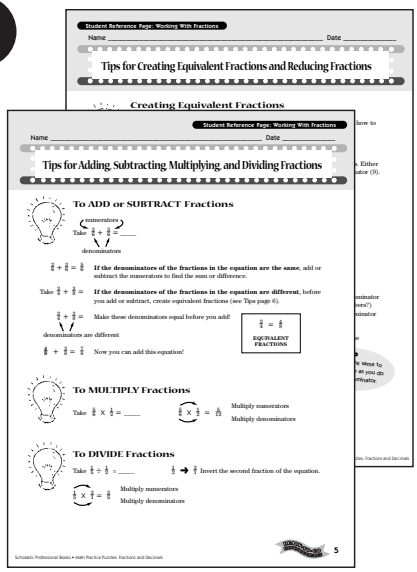

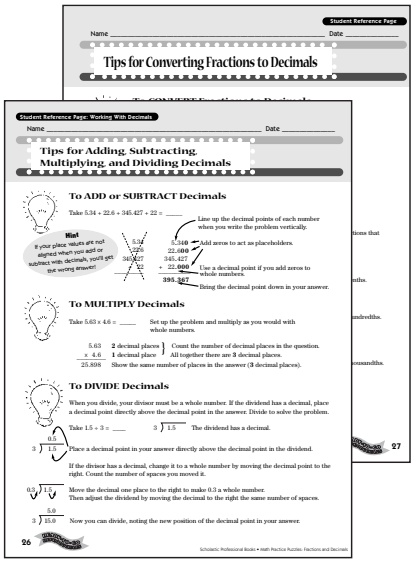

This book offers a collection of 37 fraction and decimal puzzles and activities for a broad range of skills and abilities. The book begins with activities involving fractions, progresses to decimals, and finally moves into mixed practice. The puzzles are arranged according to skill, from easy to difficult. You can match the needs of your students and target a specific skill by checking the skill description listed both in the table of contents and under the objective on each activity page.

I've included some quick-and-easy student reference pages for both fractions and decimals (pages 5–6 and 26–27). These pages teach some useful tips for students as they add, subtract, multiply, and divide fractions, work with equivalent fractions, and express fractions in simplest terms. I've also provided some tips for the basic operations with decimals and for converting fractions to decimals.

HOW TO USE THIS BOOK

Use these puzzles in the way that best suits the needs of your class. You may find it helpful to assign certain puzzles as practice work to follow a lesson, as review work, or as homework. You also may want to have students work on different puzzles depending on the skill areas in which each student needs practice. The beauty of these activities is that almost all of them are self-correcting. Whether they are solving a riddle, breaking a code, or filling in a number puzzle, students are encouraged to check each problem so that they can finish the puzzle correctly.

CONNECTIONS TO THE MATH STANDARDS

Most of the puzzles in this book target NCTM 2000 objectives listed under the Number and Operations standard. These objectives include understanding ways to represent numbers, determining meanings of operations and how they relate to one another, and computing with fluency and accuracy. This book is packed with exercises that require students to use the operations of multiplication and division in a variety of formats, including word problems and multiple-step equations.

I'm confident that your students, like mine, will enjoy this collection of puzzles and reap the benefits of practicing these essential skills.

—Bob Olenych

Math Practice Puzzles: Fractions and Decimals © Bob Olenych, Scholastic Teaching Resources

Name _____ Date _____

Tips for Adding, Subtracting, Multiplying, and Dividing Fractions

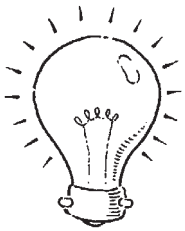

To ADD or SUBTRACT Fractions

numerators

Take $\frac{2}{6} + \frac{3}{6} =$ _____

denominators

$\frac{2}{6} + \frac{3}{6} = \frac{5}{6}$ **If the denominators of the fractions in the equation are the same**, add or subtract the numerators to find the sum or difference.

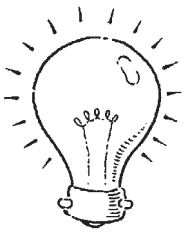

Take $\frac{2}{4} + \frac{3}{8} =$ **If the denominators of the fractions in the equation are different**, before you add or subtract, create equivalent fractions (see Tips page 6).

$\frac{2}{4} + \frac{3}{8} =$ Make these denominators equal before you add!

denominators are different

$\frac{4}{8} + \frac{3}{8} = \frac{7}{8}$ Now you can add this equation!

$\frac{2}{4} = \frac{4}{8}$

EQUIVALENT FRACTIONS

To MULTIPLY Fractions

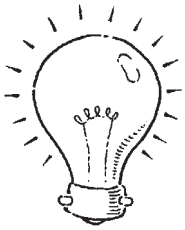

Take $\frac{5}{6} \times \frac{1}{2} =$ _____

$\frac{5}{6} \times \frac{1}{2} = \frac{5}{12}$

Multiply numerators

Multiply denominators

To DIVIDE Fractions

Take $\frac{1}{5} \div \frac{1}{2} =$ _____

$\frac{1}{2} \rightarrow \frac{2}{1}$ Invert the second fraction of the equation.

$\frac{1}{5} \times \frac{2}{1} = \frac{2}{5}$

Multiply numerators

Multiply denominators

Math Practice Puzzles: Fractions and Decimals © Bob Olenych, Scholastic Teaching Resources

Name _____ Date _____

Tips for Creating Equivalent Fractions and Reducing Fractions

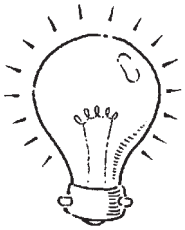

Creating Equivalent Fractions

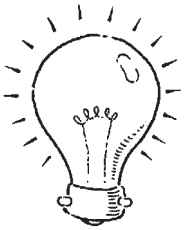

Since you can't add or subtract fractions with different denominators, knowing how to make equivalent fractions is essential.

Take $\frac{1}{9} + \frac{1}{3} =$ _____

Because the denominators are different, solving this problem is like adding apples and oranges. Either you need to add in thirds or in ninths—how do you choose? Go for the least common denominator (9). You can solve this problem by showing both fractions as ninths.

Here's how to change $\frac{1}{3}$ into ninths:

First, identify the lowest common denominator (the LCD). **9**

Ask: What number can I multiply by to get this new denominator? $\frac{1}{3} \times \mathbf{3} = \frac{?}{9}$

Multiply the numerator by that same number. $\frac{1}{3} \times \mathbf{3} = \frac{3}{9}$

So, $\frac{1}{3} = \frac{3}{9}$.

Now you can solve the problem: $\frac{1}{9} + \frac{3}{9} = \frac{4}{9}$.

Reducing Fractions to Simplest Form

1. To express a fraction in its simplest form, ask: Do the numerator and the denominator share any of the same factors? (Can they be divided by any of the same numbers?)
2. Find the largest common factor and divide both the numerator and the denominator by that number.

Take $\frac{3}{9}$ Ask: Do the numerator 3 and the denominator 9 share any of the same factors? Answer: Yes! They can both be divided by **3**, the **largest common factor**.

Tip
Always do the same to the numerator as you do to the denominator.

$$\frac{3 \div \mathbf{3}}{9 \div \mathbf{3}} = \frac{1}{3}$$

Divide the numerator 3 by **3** to get the new numerator, 1.

Divide the denominator 9 by **3** to get the new denominator, 3.

So, $\frac{3}{9} = \frac{1}{3}$.

Math Practice Puzzles: Fractions and Decimals © Bob Olenych, Scholastic Teaching Resources

Name _____ Date _____

Break the Code

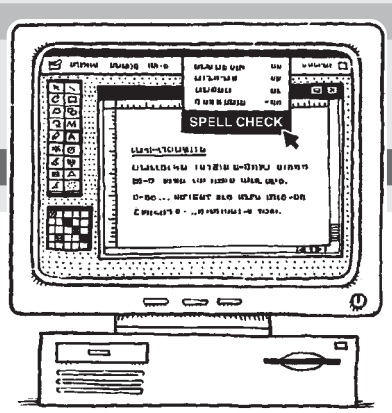

Why should you always read your work after using spell check?

Find the missing numerator or the denominator to make each pair of fractions equivalent. When you complete a problem, locate your answer in the code box below. Write the letter from each problem in the code box with the matching answer. If the answer appears in more than one code box, fill in each one with the same letter.

$\frac{1}{2} = \frac{T}{14}$ T = 7	$\frac{7}{8} = \frac{49}{E}$ E =	$\frac{4}{9} = \frac{A}{27}$ A =
$\frac{9}{10} = \frac{27}{R}$ R =	$\frac{2}{5} = \frac{W}{15}$ W =	$\frac{5}{6} = \frac{30}{H}$ H =
$\frac{4}{6} = \frac{N}{24}$ N =	$\frac{3}{7} = \frac{9}{O}$ O =	$\frac{3}{4} = \frac{M}{20}$ M =
$\frac{4}{15} = \frac{12}{I}$ I =	$\frac{5}{12} = \frac{G}{24}$ G =	$\frac{2}{3} = \frac{18}{K}$ K =
$\frac{5}{7} = \frac{U}{28}$ U =	$\frac{3}{5} = \frac{15}{Y}$ Y =	$\frac{2}{8} = \frac{S}{32}$ S =

8	56	6		T 7	36	56	25	,	30	56		27	16	21	6

15	45	8	8		8	T 7	56	12	27	8		45	16				

25	21	20	,	30	56		30	45	10	36	T 7	45	16	10	.		

Math Practice Puzzles: Fractions and Decimals © Bob Olenych, Scholastic Teaching Resources

Name _____ Date _____

Equivalent Fraction Match

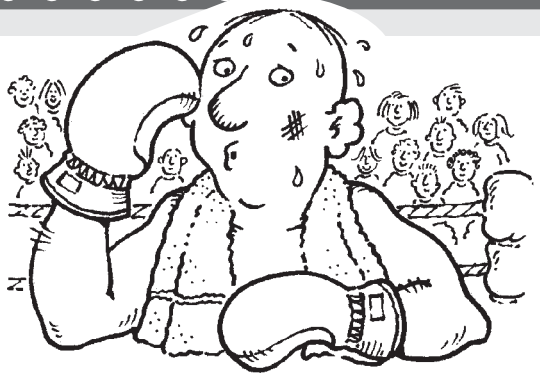

In the grid below, there are 13 columns of fractions with a fraction at the top of each column. Shade in all of the boxes directly below the fraction that have an equivalent value to the top fraction. You will decode an answer to the following question:

What four letters did the crowd chant to the man who had been in the ring with the professional wrestler?

$\frac{1}{4}$	$\frac{2}{5}$	$\frac{3}{8}$	$\frac{1}{3}$	$\frac{4}{6}$	$\frac{1}{5}$	$\frac{1}{2}$	$\frac{7}{9}$	$\frac{1}{8}$	$\frac{2}{3}$	$\frac{3}{5}$	$\frac{7}{10}$	$\frac{3}{4}$
$\frac{5}{6}$	$\frac{4}{16}$	$\frac{18}{32}$	$\frac{3}{9}$	$\frac{14}{24}$	$\frac{7}{35}$	$\frac{4}{9}$	$\frac{15}{18}$	$\frac{2}{19}$	$\frac{4}{5}$	$\frac{6}{15}$	$\frac{10}{30}$	$\frac{5}{8}$
$\frac{4}{9}$	$\frac{4}{6}$	$\frac{6}{12}$	$\frac{7}{21}$	$\frac{10}{18}$	$\frac{3}{15}$	$\frac{1}{8}$	$\frac{2}{3}$	$\frac{4}{24}$	$\frac{8}{12}$	$\frac{12}{18}$	$\frac{3}{5}$	$\frac{9}{12}$
$\frac{3}{8}$	$\frac{6}{10}$	$\frac{7}{9}$	$\frac{5}{15}$	$\frac{1}{3}$	$\frac{2}{10}$	$\frac{4}{9}$	$\frac{3}{5}$	$\frac{1}{2}$	$\frac{12}{18}$	$\frac{7}{9}$	$\frac{14}{20}$	$\frac{1}{2}$
$\frac{3}{12}$	$\frac{8}{20}$	$\frac{12}{32}$	$\frac{4}{12}$	$\frac{4}{5}$	$\frac{5}{25}$	$\frac{7}{13}$	$\frac{21}{28}$	$\frac{2}{5}$	$\frac{4}{6}$	$\frac{12}{20}$	$\frac{1}{2}$	$\frac{6}{12}$
$\frac{7}{28}$	$\frac{15}{18}$	$\frac{18}{48}$	$\frac{6}{18}$	$\frac{8}{12}$	$\frac{4}{20}$	$\frac{4}{8}$	$\frac{14}{18}$	$\frac{4}{32}$	$\frac{10}{15}$	$\frac{6}{10}$	$\frac{15}{30}$	$\frac{2}{3}$
$\frac{2}{8}$	$\frac{6}{15}$	$\frac{6}{16}$	$\frac{4}{9}$	$\frac{2}{5}$	$\frac{4}{8}$	$\frac{7}{14}$	$\frac{28}{32}$	$\frac{2}{16}$	$\frac{6}{9}$	$\frac{4}{16}$	$\frac{35}{50}$	$\frac{7}{16}$
$\frac{5}{20}$	$\frac{4}{10}$	$\frac{9}{16}$	$\frac{3}{6}$	$\frac{12}{16}$	$\frac{6}{28}$	$\frac{10}{20}$	$\frac{4}{6}$	$\frac{3}{24}$	$\frac{16}{24}$	$\frac{6}{9}$	$\frac{27}{40}$	$\frac{6}{8}$
$\frac{6}{24}$	$\frac{10}{30}$	$\frac{15}{40}$	$\frac{10}{45}$	$\frac{18}{30}$	$\frac{6}{35}$	$\frac{3}{6}$	$\frac{3}{4}$	$\frac{6}{48}$	$\frac{6}{8}$	$\frac{8}{25}$	$\frac{3}{4}$	$\frac{4}{8}$
$\frac{4}{16}$	$\frac{6}{20}$	$\frac{6}{24}$	$\frac{2}{6}$	$\frac{9}{12}$	$\frac{4}{16}$	$\frac{5}{10}$	$\frac{21}{27}$	$\frac{5}{40}$	$\frac{10}{24}$	$\frac{9}{20}$	$\frac{21}{35}$	$\frac{8}{20}$

Math Practice Puzzles: Fractions and Decimals © Bob Olenych, Scholastic Teaching Resources

Name _____ Date _____

Equal Values

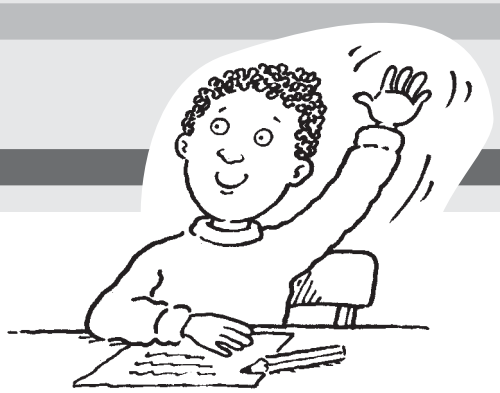

Change the improper fractions in the top boxes to mixed numbers in their simplest form. Discover the answer to the question below by writing each word from the top set of boxes in the box below with the matching answer (the mixed number in its simplest form).

When the teacher asked for a sentence containing the word "avenue," what did one student say?

AND $\frac{4}{3} = 1\frac{1}{3}$	HAVE $\frac{12}{8} =$	IS $\frac{14}{12} =$	I'LL $\frac{11}{6} =$	BEST $\frac{8}{5} =$	MY $\frac{7}{4} =$
PUPPIES $\frac{14}{10} =$	TO $\frac{13}{9} =$	FRIEND'S $\frac{5}{2} =$	RETRIEVER $\frac{11}{5} =$	SOON $\frac{18}{14} =$	ABOUT $\frac{10}{8} =$
PLAY $\frac{10}{6} =$	GOLDEN $\frac{9}{8} =$	DOG $\frac{11}{4} =$	TO $\frac{10}{7} =$	WITH $\frac{13}{12} =$	AVENUE $\frac{12}{10} =$

$1\frac{3}{4}$	$1\frac{3}{5}$	$2\frac{1}{2}$	$2\frac{3}{4}$	$1\frac{1}{6}$	$1\frac{1}{4}$
$1\frac{3}{7}$	$1\frac{1}{2}$	$1\frac{2}{5}$	AND $1\frac{1}{3}$	$1\frac{2}{7}$	$1\frac{5}{6}$
$1\frac{1}{5}$	$1\frac{1}{8}$	$2\frac{1}{5}$	$1\frac{4}{9}$	$1\frac{2}{3}$	$1\frac{1}{12}$

Math Practice Puzzles: Fractions and Decimals © Bob Olenych, Scholastic Teaching Resources

Name _____ Date _____

Greater Than

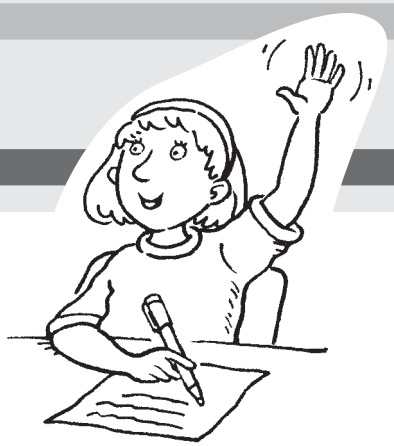

Each row has three fractions that are greater in value than the fraction in the ▲. Find those fractions and circle them. Above each fraction you circle, you will see a number and a word. Write the word in the answer code box with the matching number.

When the teacher asked for a sentence containing the word "climate," what did one student say?

▲ 1/3	9—THE 4/9	5—ALL 3/12	6—THE 6/15	12—EXPERT 4/18	12—WAS 3/6	4—BLEW 5/21
▲ 3/5	18—SEEN 16/30	16—WE 10/15	16—NONE 14/25	18—CLIMATE 7/10	4—ARRIVED 13/20	13—A 8/15
▲ 1/2	15—LIKE 3/8	9—NIGHT 5/14	13—SO 9/16	11—IT 3/4	2—COLD 5/12	7—BASE 6/10
▲ 4/6	8—OF 14/18	11—WE 15/24	7—AND 1/4	17—WE 3/6	2—MY 9/12	10—MOUNTAIN 21/24
▲ 1/4	6—DAY 1/8	5—AT 5/6	14—STEEP 4/12	14—BUZZARD 5/24	17—COULDN'T 6/16	3—WINDS 6/32
▲ 5/8	3—GROUP 11/16	10—LONG 3/6	1—THE 1/3	1—WHEN 16/24	8—ALL 3/6	15—THAT 21/32

1	2	3	4	5	6
7	8	9 THE	10	11	12
13	14	15	16	17	18

.

Math Practice Puzzles: Fractions and Decimals © Bob Olenych, Scholastic Teaching Resources

Name _____ Date _____

Least to Greatest

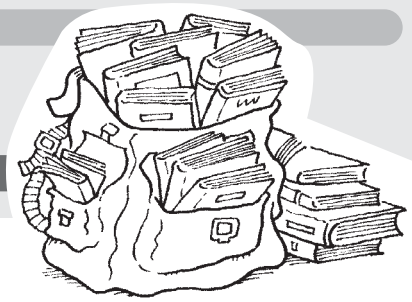

In the problems below, the smallest fraction of a set appears in a ◯ followed by five fractions to the right of the ◯. Write these remaining five fractions in order from least to greatest in the boxes below each set. Match the fraction that is in the shaded box with the answers under the code spaces at the bottom of the page. Write the word under each shaded box in the matching code space to reveal an answer to the riddle. The first one has been started for you.

How many schoolbooks can be put into an empty backpack?

1. $\frac{1}{12}$

	$\frac{1}{3}$	$\frac{1}{4}$	$\frac{1}{6}$	$\frac{3}{8}$	$\frac{5}{12}$	
LEAST	1/6	1/4				GREATEST
		the		empty		

2. $\frac{1}{30}$

	$\frac{2}{5}$	$\frac{3}{10}$	$\frac{2}{15}$	$\frac{5}{20}$	$\frac{1}{5}$	
LEAST						GREATEST
			that			

3. $\frac{1}{2}$

	$\frac{2}{3}$	$\frac{3}{4}$	$\frac{5}{8}$	$\frac{5}{6}$	$\frac{7}{12}$	
LEAST						GREATEST
		bag			because	

4. $\frac{1}{7}$

	$\frac{7}{14}$	$\frac{5}{7}$	$\frac{8}{28}$	$\frac{7}{7}$	$\frac{3}{7}$	
LEAST						GREATEST
		not		only		

5. $\frac{1}{5}$

	$\frac{4}{6}$	$\frac{4}{10}$	$\frac{4}{5}$	$\frac{7}{10}$	$\frac{13}{15}$	
LEAST						GREATEST
		one		is		

6. $\frac{2}{4}$

	$\frac{20}{32}$	$\frac{9}{16}$	$\frac{8}{8}$	$\frac{6}{8}$	$\frac{13}{16}$	
LEAST						GREATEST
				after		

ANSWER

the

____	____	____	____	____	____	____	____	____	____ .
$\frac{5}{7}$	$\frac{4}{6}$	$\frac{5}{6}$	$\frac{13}{16}$	$\frac{5}{20}$	$\frac{1}{4}$	$\frac{5}{8}$	$\frac{4}{5}$	$\frac{3}{7}$	$\frac{3}{8}$

Math Practice Puzzles: Fractions and Decimals © Bob Olenych, Scholastic Teaching Resources

Name _____ Date _____

What Did the Ocean Say to the Seashore?

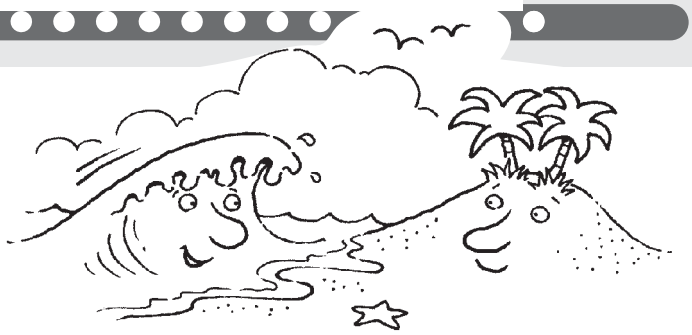

Determine the LCD (least common denominator) for each pair of fractions. Using a ruler or a straightedge, draw a line from the fraction pair to the matching LCD. Your line will go through a number and a letter. The number tells you where to write the letter in the code below to answer the riddle.

LCD of

- $\frac{2}{3}$ and $\frac{5}{6}$
- $\frac{3}{5}$ and $\frac{1}{3}$
- $\frac{1}{2}$ and $\frac{2}{7}$
- $\frac{1}{4}$ and $\frac{1}{3}$
- $\frac{2}{6}$ and $\frac{4}{9}$
- $\frac{3}{4}$ and $\frac{6}{7}$
- $\frac{2}{5}$ and $\frac{1}{2}$
- $\frac{3}{4}$ and $\frac{2}{5}$
- $\frac{7}{8}$ and $\frac{3}{5}$

- 12
- 28
- 40
- 14
- 10
- 6
- 18
- 20
- 15

LCD of

- $\frac{6}{8}$ and $\frac{1}{2}$
- $\frac{2}{3}$ and $\frac{5}{8}$
- $\frac{7}{16}$ and $\frac{3}{4}$
- $\frac{6}{7}$ and $\frac{4}{8}$
- $\frac{4}{5}$ and $\frac{3}{6}$
- $\frac{2}{3}$ and $\frac{4}{7}$
- $\frac{3}{7}$ and $\frac{6}{9}$
- $\frac{3}{4}$ and $\frac{5}{9}$
- $\frac{1}{3}$ and $\frac{6}{9}$

- 16
- 21
- 36
- 63
- 56
- 24
- 9
- 30
- 8

1	2	3	4	5	6	7	—	8	9

10	11	12	13		14	15	16	17	18
					W				

.

Math Practice Puzzles: Fractions and Decimals © Bob Olenych, Scholastic Teaching Resources

Name _____ Date _____

Find the Match

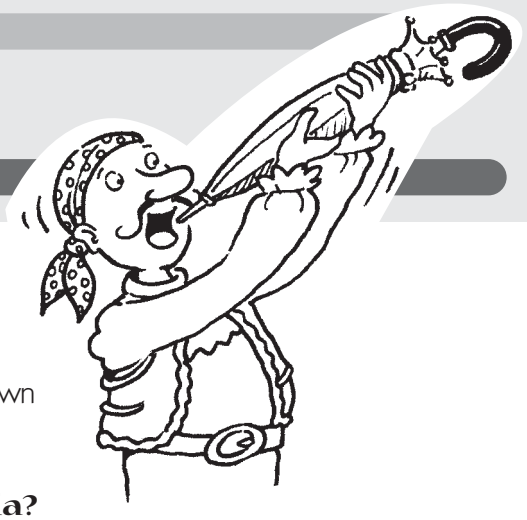

Reduce all of the fractions on the left side of the page to their lowest terms. Find the exact match in the boxes on the right. When you have found the match, take the word from the left and write it in the box with the matching answer at the right. Reveal an answer to the following question by reading down column one and then down column two.

Why did the sword swallower swallow an umbrella?

HE $6/9 =$ 2/3	**RETIRING** $12/14 =$
PUT $6/18 =$	**WANTED** $2/8 =$
DAY $2/12 =$	**AWAY** $15/21 =$
A $14/16 =$	**SOON** $6/12 =$
WOULD $3/27 =$	**HE** $10/16 =$
FOR $9/12 =$	**KNEW** $4/20 =$
TO $8/18 =$	**RAINY** $14/18 =$
SOMETHING $8/36 =$	**BE** $10/12 =$
VERY $6/10 =$	**THAT** $9/21 =$
HE $10/18 =$	**SO** $12/32 =$

COLUMN ONE	COLUMN TWO
$5/9$	$2/3$ HE
$1/5$	$1/4$
$3/7$	$4/9$
$5/8$	$1/3$
$1/9$	$2/9$
$5/6$	$5/7$
$6/7$	$3/4$
$3/5$	$7/8$
$1/2$	$7/9$
$3/8$	$1/6$.

Math Practice Puzzles: Fractions and Decimals © Bob Olenych, Scholastic Teaching Resources

Name _____ Date _____

Did You Hear? Riddles

Did you hear . . . about the construction worker's shirt collar? Never mind—

5/9		1/5	1/4	1/12	'	7/8		5/12	5/9	1/2	5/8						
1/5	5/9	4/9	7/8	1/3		6/7 S	7/8	1/4	4/9	5/9	5/8	6/7 S	.				

. . . about the woman who swallowed a fish bone? Never mind—

5/9	7/8		4/9	5/8	2/3	5/12	5/12	1/3									
2/5	5/7	1/4	1/2	5/8	6/7 S		3/4	5/8		7/9	3/5	.					

To decode these jokes, solve the addition and subtraction problems below, expressing answers in their simplest terms. Locate the answers in the code boxes under the riddles. Write the letter from each problem in the code box with the matching answer. If the answer appears in more than one code box, fill in each one with the same letter.

S = $\frac{2}{7} + \frac{4}{7} =$ 6/7	**K** = $\frac{8}{10} - \frac{3}{10} =$	**T** = $\frac{12}{16} + \frac{2}{16} =$
Y = $\frac{8}{12} - \frac{4}{12} =$	**I** = $\frac{3}{9} + \frac{2}{9} =$	**C** = $\frac{8}{10} - \frac{4}{10} =$
A = $\frac{5}{9} + \frac{1}{9} =$	**U** = $\frac{12}{18} + \frac{2}{18} =$	**M** = $\frac{4}{8} + \frac{2}{8} =$
O = $\frac{12}{16} - \frac{8}{16} =$	**E** = $\frac{15}{16} - \frac{5}{16} =$	**R** = $\frac{9}{9} - \frac{5}{9} =$
P = $\frac{6}{15} + \frac{3}{15} =$	**N** = $\frac{8}{12} - \frac{7}{12} =$	**H** = $\frac{5}{14} + \frac{5}{14} =$
L = $\frac{9}{12} - \frac{4}{12} =$		**D** = $\frac{5}{10} - \frac{3}{10} =$

Math Practice Puzzles: Fractions and Decimals © Bob Olenych, Scholastic Teaching Resources

Name _____ Date _____

Sticky Code

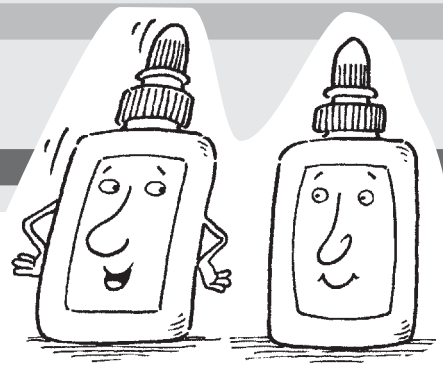

To decode this puzzle, complete all of the problems, expressing answers in their simplest terms. Locate the answers in the code boxes below. Write the letter from each problem in the code box with the matching answer. If the answer appears in more than one code box, fill in each one with the same letter.

What did one bottle of glue say to the other?

$\frac{9}{8} - \left(\frac{3}{8} + \frac{2}{8}\right) =$ 4/8 = 1/2	= R	$\left(\frac{10}{9} - \frac{4}{9}\right) + \frac{1}{9} =$	= T
$\left(\frac{10}{12} - \frac{6}{12}\right) + \frac{6}{12} =$	= A	$\frac{12}{15} - \left(\frac{5}{15} + \frac{4}{15}\right) =$	= K
$\frac{3}{6} + \left(\frac{6}{6} - \frac{3}{6}\right) =$	= I	$\left(\frac{7}{7} - \frac{3}{7}\right) + \frac{1}{7} =$	= H
$\left(\frac{8}{9} - \frac{4}{9}\right) + \frac{2}{9} =$	= N	$\frac{3}{10} + \left(\frac{9}{10} - \frac{3}{10}\right) =$	= S
$\frac{9}{10} - \left(\frac{3}{10} + \frac{2}{10}\right) =$	= G	$\left(\frac{10}{16} + \frac{4}{16}\right) - \frac{12}{16} =$	= L
$\left(\frac{7}{8} - \frac{4}{8}\right) + \frac{3}{8} =$	= E	$\frac{10}{12} - \left(\frac{7}{12} + \frac{2}{12}\right) =$	= C
$\frac{10}{14} + \left(\frac{7}{14} - \frac{5}{14}\right) =$	= O	$\left(\frac{13}{9} - \frac{7}{9}\right) + \frac{2}{9} =$	= V
$\left(\frac{1}{8} + \frac{7}{8}\right) - \frac{3}{8} =$	= Y	$\frac{4}{15} + \left(\frac{14}{15} - \frac{9}{15}\right) =$	= W

3/5	3/4	3/5	1	1/8	1/8	1/12	3/4	R 1/2	7/9	5/6	1	2/3	1/8	5/8
5/7	5/6	8/9	3/4	7/9	6/7	9/10	7/9	1	1/12	1/5			
7/9	6/7	2/5	3/4	7/9	5/7	3/4	R 1/2	.					

Math Practice Puzzles: Fractions and Decimals © Bob Olenych, Scholastic Teaching Resources

Name _____ Date _____

Mixed Number Search

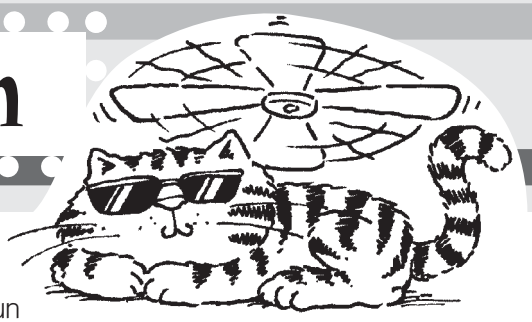

Solve the problems carefully, expressing all answers in simplest terms. Locate and cross out each of the correct answers in the grid. (Answers run horizontally across two or more boxes, left to right.) When you have finished, 24 boxes will remain. Write the remaining letters in order from left to right and top to bottom to reveal the answer to the following riddle.

Why did the cat sleep with the ceiling fan on?

$5\frac{3}{8} + 7\frac{2}{8} =$	**$12\frac{5}{8}$**	$6\frac{7}{9} - 2\frac{4}{9} =$		$2\frac{2}{3} + 2\frac{2}{3} =$		$9\frac{8}{12} - 4\frac{1}{12} =$	
$13\frac{1}{4}$ + $20\frac{1}{4}$		$12\frac{8}{12}$ − $4\frac{6}{12}$		$4\frac{6}{8}$ + $7\frac{4}{8}$		$24\frac{9}{14}$ − $11\frac{5}{14}$	
$4\frac{2}{6} + 8\frac{2}{6} =$		$7\frac{5}{7} - 2\frac{4}{7} =$		$4\frac{5}{10} + 3\frac{3}{10} =$		$9\frac{7}{8} - 2\frac{3}{8} =$	
$2\frac{1}{3}$ + $9\frac{1}{3}$		$14\frac{9}{12}$ − $3\frac{3}{12}$		$11\frac{5}{8}$ + $11\frac{4}{8}$		$7\frac{4}{5}$ − $2\frac{2}{5}$	

H 3	G 5	D $\frac{1}{7}$	E 3	W 4	A $\frac{7}{11}$	N 4	T $\frac{1}{3}$
N 7	T 2	H 1	I 2	S $\frac{5}{8}$	S 2	H 3	I $\frac{1}{8}$
R 1	T 3	S $\frac{2}{7}$	E 4	D 3	B 1	O 2	Y $\frac{2}{3}$
T 3	O 9	B $\frac{9}{10}$	S 3	A 3	M $\frac{1}{2}$	E 7	A $\frac{1}{3}$
H 5	I $\frac{7}{12}$	V 3	S 5	T $\frac{2}{5}$	E 2	A 8	R $\frac{1}{6}$
R 2	Y 5	H 7	E $\frac{4}{5}$	C 9	O 1	U 1	L $\frac{2}{3}$
D 1	S 1	N $\frac{1}{2}$	O 8	W 1	I 2	N $\frac{1}{4}$	O 7
L 6	C 4	R 5	E $\frac{1}{3}$	A 3	T 3	E 7	D $\frac{1}{2}$

_____ _____ _____ _____ _____ _____ _____ _____ _____ _____ _____ _____

_____ _____ _____ _____ _____ _____ _____ _____ _____ _____ _____ _____

Math Practice Puzzles: Fractions and Decimals © Bob Olenych, Scholastic Teaching Resources

Name _____ Date _____

Why Couldn't the Great Houdini Ever Answer the Phone?

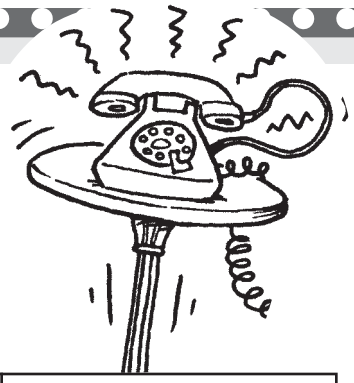

To answer the riddle, solve all of the problems, expressing answers in simplest terms. Locate your answers in the code boxes. Write the letter from each problem in the code box with the matching answer. If the answer appears in more than one code box, fill in each one with the same letter.

N $\frac{2}{3} + \frac{1}{4} =$ $\frac{11}{12}$	**L** $\frac{2}{6} + \frac{3}{10} =$	**C** $\frac{4}{9} + \frac{2}{3} =$	**E** $\frac{3}{4} + \frac{2}{5} =$
A $\frac{4}{8} + \frac{10}{12} =$	**D** $\frac{4}{6} + \frac{1}{2} =$	**H** $\frac{2}{4} + \frac{3}{6} =$	**W** $\frac{2}{10} + \frac{6}{15} =$
Y $\frac{4}{5} + \frac{1}{3} =$	**T** $\frac{3}{5} + \frac{2}{10} =$	**U** $\frac{3}{4} + \frac{4}{8} =$	**M** $\frac{2}{9} + \frac{3}{6} =$
I $\frac{4}{8} + \frac{1}{3} =$	**P** $\frac{3}{7} + \frac{1}{2} =$	**G** $\frac{6}{15} + \frac{2}{3} =$	**S** $\frac{2}{4} + \frac{4}{10} =$

$\frac{4}{5}$	1	$1\frac{3}{20}$

$\frac{13}{18}$	$1\frac{1}{3}$	$1\frac{1}{15}$	$\frac{5}{6}$	$1\frac{1}{9}$	$\frac{5}{6}$	$1\frac{1}{3}$	N $\frac{11}{12}$

$\frac{3}{5}$	$1\frac{1}{3}$	$\frac{9}{10}$

$1\frac{1}{3}$	$\frac{19}{30}$	$\frac{3}{5}$	$1\frac{1}{3}$	$1\frac{2}{15}$	$\frac{9}{10}$

$\frac{4}{5}$	$\frac{5}{6}$	$1\frac{3}{20}$	$1\frac{1}{6}$

$1\frac{1}{4}$	$\frac{13}{14}$

.

Math Practice Puzzles: Fractions and Decimals © Bob Olenych, Scholastic Teaching Resources

Name _____ Date _____

Low-Grade Infection

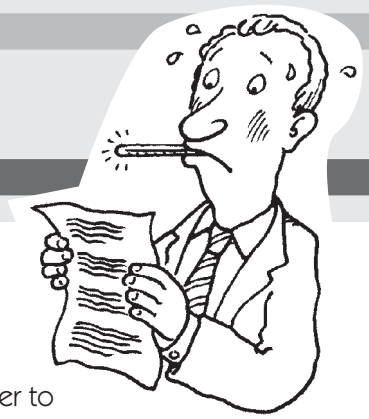

Why did the boy's dad suffer from a low-grade infection?

Solve these subtraction problems, expressing your answers in simplest terms. Match each answer from the top boxes with a fraction in the boxes below. Discover the answer to the riddle by writing each word from the top set of boxes in the box below with the matching answer.

HE $\frac{5}{6} - \frac{3}{8}$	**SAW** $\frac{5}{6} - \frac{5}{10}$	**FELT** $\frac{2}{4} - \frac{2}{5}$	**CARD** $\frac{7}{8} - \frac{2}{3}$
HIS $\frac{2}{3} - \frac{2}{4} = \frac{1}{6}$	**TO** $\frac{8}{9} - \frac{1}{2} =$	**ALWAYS** $\frac{3}{4} - \frac{5}{10} =$	**SICK** $\frac{3}{5} - \frac{1}{3} =$
SCHOOL $\frac{4}{12} - \frac{2}{8}$	**STOMACH** $\frac{5}{6} - \frac{1}{3}$	**SON'S** $\frac{5}{8} - \frac{2}{4}$	**TIME** $\frac{7}{9} - \frac{3}{4}$
HE $\frac{4}{5} - \frac{3}{6} =$	**HIS** $\frac{14}{15} - \frac{4}{5} =$	**EVERY** $\frac{4}{6} - \frac{1}{4} =$	**REPORT** $\frac{7}{9} - \frac{2}{6} =$

$\frac{5}{12}$	$\frac{1}{36}$	$\frac{3}{10}$	$\frac{1}{3}$
$\frac{2}{15}$	$\frac{1}{8}$	$\frac{1}{12}$	$\frac{4}{9}$
$\frac{5}{24}$	$\frac{11}{24}$	$\frac{1}{4}$	$\frac{1}{10}$
$\frac{4}{15}$	7/18	**HIS** $\frac{1}{6}$	$\frac{1}{2}$

Math Practice Puzzles: Fractions and Decimals © Bob Olenych, Scholastic Teaching Resources

Name _____ Date _____

Humpty Dumpty Riddle

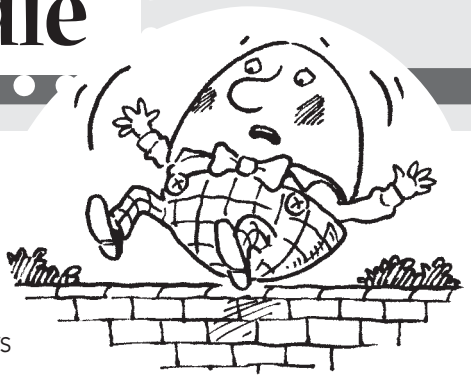

Why did Humpty Dumpty have a great fall?

Solve all of the problems, remembering to express all answers in their lowest terms. Locate your answers in the boxes below. Write the letter from each problem in the code box with the matching answer. If the answer appears in more than one code box, fill in each one with the same letter.

G $4\frac{5}{12} - 2\frac{1}{6} =$ $2\frac{1}{4}$	**A** $3\frac{4}{5} + 4\frac{1}{2} =$	**P** $1\frac{1}{3} + 3\frac{4}{9} =$
F $8\frac{5}{6} - 4\frac{1}{4}$	**I** $2\frac{1}{4} + 3\frac{1}{2}$	**N** $6\frac{3}{4} - 1\frac{1}{3}$
U $3\frac{5}{6} + 2\frac{1}{5} =$	**E** $3\frac{6}{9} - 2\frac{1}{6} =$	**K** $4\frac{3}{5} + 2\frac{2}{3} =$
T $4\frac{4}{5} - 1\frac{1}{10}$	**R** $2\frac{3}{8} + 2\frac{1}{3}$	**M** $5\frac{7}{12} - 1\frac{2}{4}$
O $7\frac{2}{3} + 1\frac{3}{4} =$	**L** $5\frac{8}{9} - 4\frac{2}{3} =$	**B** $3\frac{1}{4} + 3\frac{1}{6} =$

$3\frac{7}{10}$	$9\frac{5}{12}$

$4\frac{1}{12}$	$8\frac{3}{10}$	$7\frac{4}{15}$	$1\frac{1}{2}$

$6\frac{1}{30}$	$4\frac{7}{9}$

$4\frac{7}{12}$	$9\frac{5}{12}$	$4\frac{17}{24}$

$8\frac{3}{10}$

$6\frac{5}{12}$	$9\frac{5}{12}$	$4\frac{17}{24}$	$5\frac{3}{4}$	$5\frac{5}{12}$	G $2\frac{1}{4}$

$4\frac{7}{12}$	$8\frac{3}{10}$	$1\frac{2}{9}$	$1\frac{2}{9}$

.

Math Practice Puzzles: Fractions and Decimals © Bob Olenych, Scholastic Teaching Resources

Name _____ Date _____

What's His Reason?

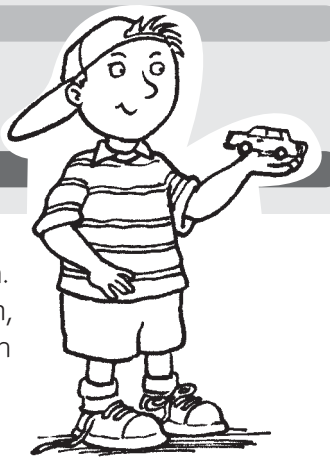

In this activity you will be renaming a mixed number in order to create an improper fraction. Your purpose is to find the missing numerator or denominator. When you solve the problem, locate the answer in the code below. Write the letter from the problem above the answer in the code. If the answer appears in more than one box, fill in each one with the same letter.

Why did the preschooler take his toy car to school?

$7\frac{1}{4} = 6\frac{\mathbf{A}}{4}$ A =	$5\frac{5}{12} = 4\frac{17}{\mathbf{R}}$ R =	$4\frac{1}{5} = 3\frac{\mathbf{O}}{5}$ O =
$6\frac{1}{7} = 5\frac{\mathbf{S}}{7}$ S =	$11\frac{3}{8} = 10\frac{\mathbf{D}}{8}$ D =	$8\frac{7}{12} = 7\frac{\mathbf{T}}{12}$ T =
$4\frac{2}{4} = 3\frac{6}{\mathbf{P}}$ P =	$7\frac{2}{7} = 6\frac{\mathbf{C}}{7}$ C =	$9\frac{6}{15} = 8\frac{\mathbf{U}}{15}$ U =
$9\frac{4}{11} = 8\frac{\mathbf{B}}{11}$ B = 15	$4\frac{3}{14} = 3\frac{\mathbf{H}}{14}$ H =	$5\frac{5}{9} = 4\frac{\mathbf{Y}}{9}$ Y =
$3\frac{5}{8} = 2\frac{\mathbf{V}}{8}$ V =	$8\frac{3}{4} = 7\frac{\mathbf{I}}{4}$ I =	$7\frac{7}{16} = 6\frac{\mathbf{L}}{16}$ L =
$2\frac{3}{7} = 1\frac{\mathbf{E}}{7}$ E =		$6\frac{4}{14} = 5\frac{\mathbf{W}}{14}$ W =

19	17	10		23	7	19	19	23	10		B 15	6	14	'	8								
4	21	12	4	6	8	10		18	5	8		19	6										
11	12	7	13	10		17	7	8		19	10	5	9	17	10	12							
21	4		19	17	10		18	5	23	23	.												

Math Practice Puzzles: Fractions and Decimals © Bob Olenych, Scholastic Teaching Resources

Name _____ Date _____

Let's Fly South

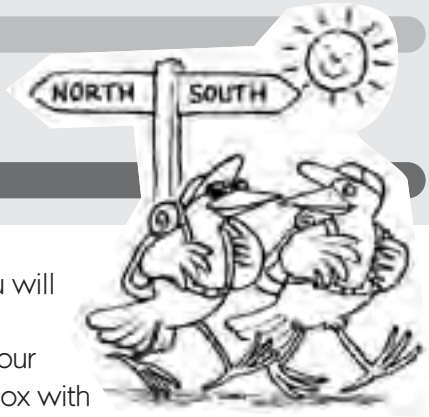

Be especially careful with the problems in this activity. In more than half of them, you will need to rename the mixed number as an improper fraction before you can subtract. When you solve the problems and express the answers in the lowest terms, locate your answers in the code boxes below. Write the letter from each problem in the code box with the matching answer. If the answer appears in more than one code box, fill in each one with the same letter.

Why do birds fly south for the winter?

U $5\frac{1}{6} - 2\frac{5}{6} =$ $2\frac{1}{3}$	**G** $12\frac{2}{9} - 7\frac{2}{3} =$	**H** $3\frac{7}{8} - 2\frac{5}{8} =$
E $8\frac{3}{8} - 4\frac{7}{8}$	**C** $17\frac{3}{4} - 9\frac{3}{12}$	**W** $5\frac{5}{6} - 2\frac{2}{3}$
O $7\frac{10}{12} - 3\frac{7}{12} =$	**N** $7\frac{1}{4} - 3\frac{3}{5} =$	**D** $10\frac{2}{8} - 7\frac{3}{4} =$
M $14\frac{2}{7} - 8\frac{8}{14}$	**I** $9\frac{1}{5} - 2\frac{3}{5}$	**L** $12\frac{2}{7} - 9\frac{9}{14}$
T $5\frac{1}{3} - 1\frac{3}{4} =$	**A** $11\frac{2}{5} - 3\frac{7}{10} =$	**K** $7\frac{1}{3} - 2\frac{2}{3} =$

$6\frac{3}{5}$	$3\frac{7}{12}$	$3\frac{1}{6}$	$4\frac{1}{4}$	U $2\frac{1}{3}$	$2\frac{9}{14}$	$2\frac{1}{2}$	$3\frac{7}{12}$	$7\frac{7}{10}$	$4\frac{2}{3}$	$3\frac{1}{2}$

$3\frac{7}{12}$	$1\frac{1}{4}$	$3\frac{1}{2}$	$5\frac{5}{7}$	$5\frac{5}{7}$	U $2\frac{1}{3}$	$8\frac{1}{2}$	$1\frac{1}{4}$	$3\frac{7}{12}$	$4\frac{1}{4}$	$4\frac{1}{4}$

$2\frac{9}{14}$	$4\frac{1}{4}$	$3\frac{13}{20}$	$4\frac{5}{9}$	$3\frac{7}{12}$	$4\frac{1}{4}$	$3\frac{1}{6}$	$7\frac{7}{10}$	$2\frac{9}{14}$	$4\frac{2}{3}$	.

Math Practice Puzzles: Fractions and Decimals © Bob Olenych, Scholastic Teaching Resources

Name _____ Date _____

39 Errors

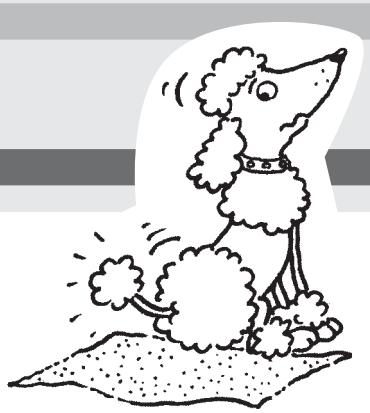

The multiplication grid contains 39 errors. Check all of the answers carefully. When you find a mistake, correct it, and shade in the box. When you have finished shading in the boxes with errors, you will reveal an answer to the following riddle.

What did the poodle say when it sat on some sandpaper?

x	1/2	4	1/9	1/5	1/7	8	3	1/6	1/3	9	5	1/4	2	1/10
1/4	1/8	4/4	1/36	1/20	1/28	8/4	3/4	1/24	1/16 **1/12**	4/5	4/5	1/16	2/4	1/40
1/3	1/6	4/3	1/27	1/15	3/7	8/3	1/9	1/18	1/12	9/3	5/3	1/12	2/3	1/30
1/8	1/15	8/4	1/64	1/40	8/7	8/8	1/24	1/48	1/21	8/9	5/8	4/8	8/2	10/8
1/2	1	4/2	2/9	1/10	2/7	8/2	1/6	1/12	1/4	9/2	5/2	2/4	2/2	1/20
1/6	1/8	6/4	1/48	1/30	1/36	8/6	1/18	1/36	1/9	9/6	5/6	4/6	6/2	1/60
1/5	1/7	5/4	1/45	1/25	1/30	5/8	1/15	1/30	1/15	9/5	5/5	4/5	2/5	1/50
7	2/7	28	9/7	7/5	7/7	56	21	7/6	7/3	63	35	4/7	14	7/10

Math Practice Puzzles: Fractions and Decimals © Bob Olenych, Scholastic Teaching Resources

Name _____ Date _____

Cross Them Out

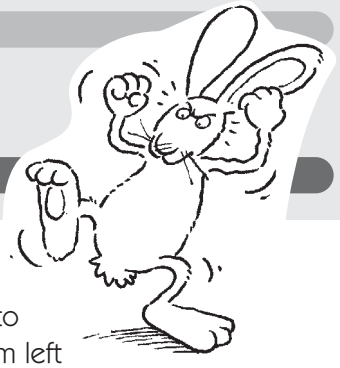

Solve all of the problems below, remembering to express all answers in the lowest terms. Locate and cross out each of the correct answers in the grid. (Answers run horizontally, left to right.) When you have finished, 27 boxes will remain. Write the remaining letters in order from left to right and top to bottom to reveal the answer to the following riddle.

What happens to a rabbit when it gets very angry?

$3\frac{1}{4} \times 2\frac{2}{5} = 7\frac{4}{5}$	$1\frac{6}{8} \times 3\frac{1}{5} =$	$3\frac{1}{6} \times 2\frac{2}{5} =$	$4\frac{1}{3} \times 1\frac{1}{8} =$
$4\frac{1}{2} \times 2\frac{2}{3} =$	$6\frac{2}{3} \times 4\frac{1}{4} =$	$4\frac{2}{3} \times 3\frac{3}{7} =$	$5\frac{1}{4} \times 2\frac{3}{7} =$
$3\frac{1}{3} \times 2\frac{1}{5} =$	$4\frac{1}{5} \times 2\frac{1}{3} =$	$3\frac{3}{4} \times 2\frac{4}{5} =$	$5 \times 2\frac{1}{2} =$
$8 \times 6\frac{1}{2} =$	$4\frac{1}{5} \times 1\frac{4}{7} =$	$6\frac{2}{3} \times 1\frac{3}{5} =$	$2\frac{2}{4} \times 1\frac{2}{4} =$

T 1	**A** 7	**K** $\frac{3}{5}$	**H** 2	**U** 1	**N** 0	**D** $\frac{2}{3}$	**E** 2
R 1	**T** 2	**H** $\frac{3}{4}$	**B** 2	**I** 7	**D** $\frac{1}{3}$	**U** 4	**N** 4
N 1	**T** 5	**O** $\frac{3}{5}$	**Y** 2	**R** 2	**E** $\frac{1}{4}$	**H** 6	**E** $\frac{3}{5}$
T 2	**H** 8	**E** $\frac{1}{3}$	**R** 1	**R** 0	**E** $\frac{1}{2}$	**A** 4	**L** $\frac{1}{3}$
L 2	~~**B**~~ 7	~~**C**~~ $\frac{4}{5}$	**Y** 1	**T** 9	**R** $\frac{4}{5}$	**G** 7	**E** $\frac{1}{6}$
T 9	**S** $\frac{1}{4}$	**P** 1	**K** 2	**H** $\frac{8}{9}$	**B** 1	**R** 6	**O** $\frac{2}{4}$
P 1	**R** 4	**O** $\frac{7}{8}$	**P** 8	**I** $\frac{3}{4}$	**B** 1	**A** 2	**R** $\frac{1}{2}$
N 2	**M** $\frac{5}{8}$	**G** 3	**L** $\frac{3}{4}$	**A** 3	**D** $\frac{5}{7}$	**E** 5	**N** 2

Math Practice Puzzles: Fractions and Decimals © Bob Olenych, Scholastic Teaching Resources

Name _____ Date _____

Gone Fishing

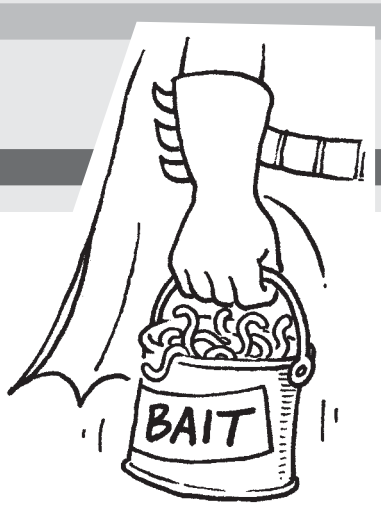

Why couldn't Batman go bass fishing?

Solve all of the problems, expressing answers in simplest terms. Locate your answers in the code boxes. Write the letter from each problem in the code box with the matching answer. If the answer appears in more than one code box, fill in each one with the same letter.

E = $\frac{6}{8} \div \frac{3}{6} =$

D = $\frac{1}{2} \div \frac{3}{4} =$

B = $\frac{3}{4} \div \frac{9}{12} =$

S = $4 \div \frac{8}{10} =$

F = $\frac{2}{3} \div \frac{4}{12} =$

O = $7 \div \frac{14}{15} =$

N = $\frac{4}{5} \div \frac{2}{3} =$

H = $\frac{5}{6} \div \frac{7}{12} =$

I = $\frac{4}{6} \div \frac{2}{5} =$

T = $\frac{1}{4} \div \frac{8}{12} =$

M = $5 \div \frac{1}{3} =$

A = $\frac{3}{8} \div \frac{6}{2} =$

W = $\frac{7}{8} \div \frac{3}{12} =$

R = $\frac{3}{5} \div \frac{3}{9} =$

L = $\frac{5}{9} \div \frac{3}{18} =$

$1\frac{3}{7}$	$1\frac{2}{3}$	5

$3\frac{1}{3}$	$1\frac{2}{3}$	$\frac{3}{8}$	$\frac{3}{8}$	$3\frac{1}{3}$	$1\frac{1}{2}$

2	$1\frac{4}{5}$	$1\frac{2}{3}$	$1\frac{1}{2}$	$1\frac{1}{5}$	$\frac{2}{3}$

$1\frac{4}{5}$	$7\frac{1}{2}$	1	$1\frac{2}{3}$	$1\frac{1}{5}$

$\frac{1}{8}$	$\frac{3}{8}$	$1\frac{1}{2}$

$\frac{1}{8}$	$3\frac{1}{3}$	$3\frac{1}{3}$

$\frac{3}{8}$	$1\frac{3}{7}$	$1\frac{1}{2}$

$3\frac{1}{2}$	$7\frac{1}{2}$	$1\frac{4}{5}$	15	5

.

Math Practice Puzzles: Fractions and Decimals © Bob Olenych, Scholastic Teaching Resources

Name _____ Date _____

Tic-Tac-Toe #1

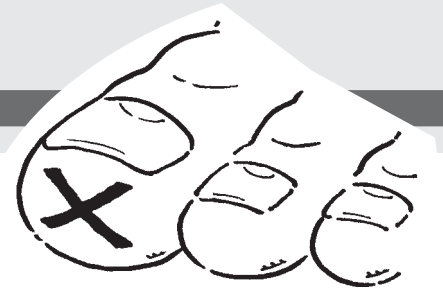

Solve all of the problems. If your answer is a **whole number**, give that space an **X**, but if your answer is a **mixed number**, give it an **O**. Any three **X**s or **O**s in a straight line wins.

$8\frac{2}{3} \div 2\frac{2}{6} = 3\frac{5}{7}$ O	$5\frac{1}{6} \div 4\frac{2}{3} =$	$3\frac{3}{4} \div 1\frac{2}{8} =$
$4\frac{2}{4} \div 2\frac{1}{4} =$	$5\frac{2}{5} \div 1\frac{4}{5} =$	$4\frac{2}{8} \div 3\frac{2}{4} =$
$3\frac{3}{9} \div 2\frac{4}{12} =$	$7\frac{1}{2} \div 3\frac{3}{5} =$	$6\frac{2}{8} \div 3\frac{1}{3} =$

Math Practice Puzzles: Fractions and Decimals © Bob Olenych, Scholastic Teaching Resources

Name _____ Date _____

Tips for Adding, Subtracting, Multiplying, and Dividing Decimals

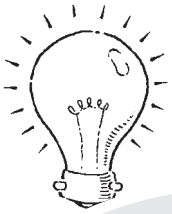

To ADD or SUBTRACT Decimals

Take 5.34 + 22.6 + 345.427 + 22 = _____

Hint
If your place values are not aligned when you add or subtract with decimals, you'll get the wrong answer!

5.34	5.34**0**
22.6	22.6**00**
345.427	345.427
+ 22	+ 22.**000**
	395.367

Line up the decimal points of each number when you write the problem vertically.

Add zeros to act as placeholders.

Use a decimal point if you add zeros to whole numbers.

Bring the decimal point down in your answer.

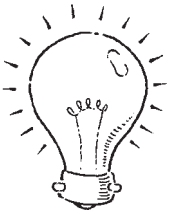

To MULTIPLY Decimals

Take 5.63 x 4.6 = _____ Set up the problem and multiply as you would with whole numbers.

5.63	**2** decimal places	Count the number of decimal places in the question.
x 4.6	**1** decimal place	All together there are **3** decimal places.
25.898	Show the same number of places in the answer (**3** decimal places).	

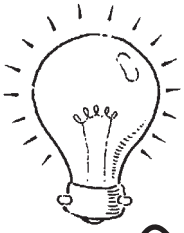

To DIVIDE Decimals

When you divide, your divisor must be a whole number. If the dividend has a decimal, place a decimal point directly above the decimal point in the answer. Divide to solve the problem.

Take 1.5 ÷ 3 = ____ 3) 1.5 The dividend has a decimal.

0.5
3) 1.5 Place a decimal point in your answer directly above the decimal point in the dividend.

If the divisor has a decimal, change it to a whole number by moving the decimal point to the right. Count the number of spaces you moved it.

0.3) 1.5 Move the decimal one place to the right to make 0.3 a whole number.
Then adjust the dividend by moving the decimal to the right the same number of spaces.

5.0
3) 15.0 Now you can divide, noting the new position of the decimal point in your answer.

Math Practice Puzzles: Fractions and Decimals © Bob Olenych, Scholastic Teaching Resources

Student Reference Page

Name _____ Date _____

Tips for Converting Fractions to Decimals

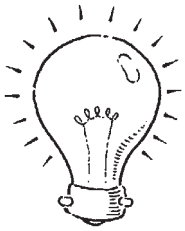

To CONVERT Fractions to Decimals

If you're working with a fraction with the denominator 10, 100, or 1000:

$\frac{7}{10} = .7$ **1** decimal place (tenths)

$\frac{12}{100} = .12$ **2** decimal places (hundredths)

$\frac{374}{1000} = .374$ **3** decimal places (thousandths)

1. Count the number of zeros in the denominator.

2. Use the number of zeros you counted to show the number of decimal places you'll need in your answer.

BUT if the denominator is **not** 10, 100, or 1000 (or any multiple of 10), create equivalent fractions that show tenths, hundredths, or thousandths.

Tenths

$2/5 = \mathbf{4/10} = .4$

Here, 5 is a factor of 10.
Create an equivalent fraction with tenths.

Hundredths

$3/4 = \mathbf{75/100} = .75$

Here, 4 is a factor of 100.
Create an equivalent fraction with hundredths.

Thousandths

$1/8 = \mathbf{125/1000} = .125$

Here, 8 is a factor of 1000.
Create an equivalent fraction with thousandths.

Math Practice Puzzles: Fractions and Decimals © Bob Olenych, Scholastic Teaching Resources

Name _____ Date _____

Surfer Boy

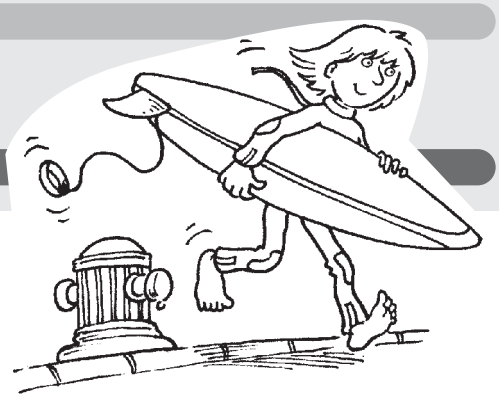

Why did the surfer boy hurry across the busy street?

Add each problem carefully and find your answers in the code boxes below.
Write the letter from each problem in the code box with the matching answer.
If the answer appears in more than one code box, fill in each one with the same letter.

Y 34.00 694.37 + 381.50 **1,109.87**	**E** 87 + 6.394	**I** 3.82 + .397	**A** .936 .247 + .663
R 58.3 + 247.69	**L** 37.643 49 + 65	**W** 375.2 24.38 + 4.547	**P** 2.45 3.94 + 8.07
G 83.64 3.9 + 78.06	**N** 4.846 + .349	**M** 39.007 4.8 + 24.09	**S** 24.6 36.9 + 55
O 293.4 4.57 + 62.069	**D** 923.76 7.694 + .801	**H** 73.52 + 6.381	**T** 49.36 74.21 + 81.32

79.901	93.394		116.5	4.217	67.897	14.46	151.643	Y 1109.87
404.127	1.846	5.195	204.89	93.394	932.255		204.89	360.039
165.60	93.394	204.89		204.89	360.039		204.89	79.901	93.394
360.039	204.89	79.901	93.394	305.99		204.89	4.217	932.255	93.394

Math Practice Puzzles: Fractions and Decimals © Bob Olenych, Scholastic Teaching Resources

Name _____ Date _____

Crack the Code #1

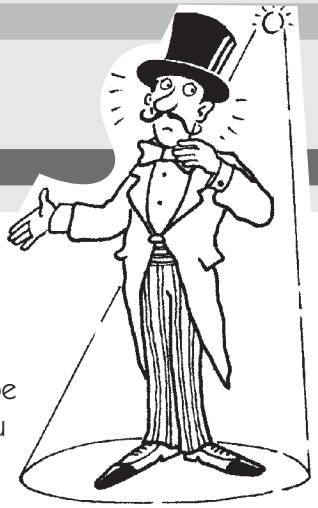

What bad news did the ringmaster at the circus convey to the audience?

Solve each of the addition problems carefully. (Problems that are written horizontally can be rewritten vertically.) Match your answer with the correct answer in the code box. When you find that match, write the word from the question box above the answer.

BUT 56.4 + 3.37 + 8.335 = 68.105	**HERE** 24.79 3.6 + 6.824	**MAN** 79.0 + 3.94 + 68.36 =	**BE** 724.1 4.932 + 84
SEEN 32.71 .769 + 734	**TONIGHT** 487.8 + 8.8 + 63.42 =	**APOLOGIZE** 24 .71 + 7.1	**MUST** 97.8 + 4.838 + 53.9 =
INVISIBLE 38.6 + 3.86 + .386 =	**WE** 78.29 3.7 + .638	**WON'T** 47.2 + 3.94 + 456.8 =	**THE** 59.846 2.3 + 3.71

82.628	156.538	31.81	BUT 68.105
65.856	42.846	151.30	507.94
813.032	767.479	35.214	560.02

Math Practice Puzzles: Fractions and Decimals © Bob Olenych, Scholastic Teaching Resources

Name _____ Date _____

Let's Play Bingo

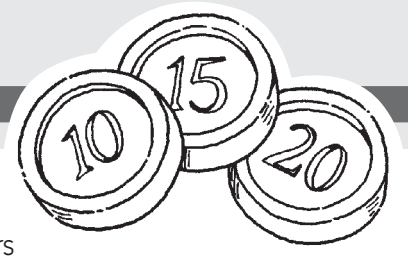

Solve the problems below and locate your answers in the bingo grid. (The problems that are written horizontally can be rewritten vertically.) Circle the answers you find in the grid. Any five answers in a line horizontally, vertically, or diagonally is a BINGO.

13.084 − .078 = 13.006	48 – 44.394 =	5.8 − 3.9 =	2.9 – 1.13 =	47.62 − 31.74 =
17.9 – 3.7 =	58.09 − 3.84 =	16.24 − 4.977 =	5 – 1.33 =	92.4 – 6.9 =
36.5 − 24.055 =	3.6 – 1.43 =	77.8 – 24.3 =	94.7 − 3.9 =	26.3 – 15.8 =

B	I	N	G	O
15.88	2.47	54.25	79.8	1.9
12.445	64.28	28.7	11.263	85.5
34.75	2.629	90.8	47.2	3.606
2.17	1.77	14.2	10.5	3.67
6.08	53.5	33.74	13.006	6.15

Math Practice Puzzles: Fractions and Decimals © Bob Olenych, Scholastic Teaching Resources

Name _____ Date _____

What's the Difference?

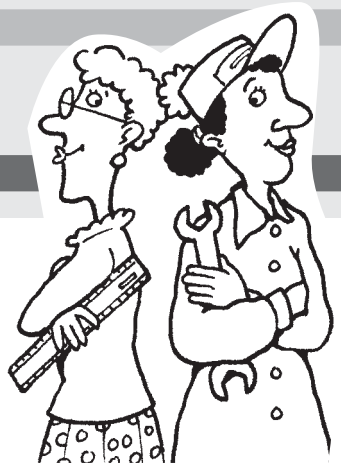

What's the difference between school teachers and train engineers?

To answer the riddle, solve each of the problems below. Match your answer with the correct answer in the code box. Write the word from the problem above the matching answer in the code box.

THE 247.06 – 49.73 197.33	**THE** 389.435 – 27.778	**THE** 901.35 – 3.244	**MIND** 800 – 2.45
TEACHERS 374.94 – 23.77	**WHILE** 45.693 – 42.848	**ENGINEERS** 82.34 – 4.55	**MIND** 800.5 – 157.8
SCHOOL 34.757 – 24.798	**TRAIN** 444.55 – 39.39	**TRAIN** 914.34 – 29.86	**TRAIN** 63.4 – 48.345

9.959	351.17	15.055	361.657	642.7	2.845

THE 197.33	884.48	77.79	797.55	898.106	405.16

.

Math Practice Puzzles: Fractions and Decimals © Bob Olenych, Scholastic Teaching Resources

Name _____ Date _____

Shapely Math

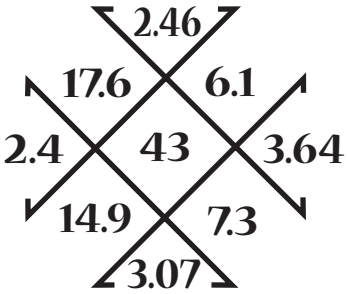

Study the shapes in equations 1–6. Each shape has only one match in the number grids at the right. Use the shapes to fill in the missing numbers in the equations. Solve each number sentence. Check your answers against the scrambled answers below.

27.2	3.06	24.3
0.83	86	6.33
64.1	5.5	4.07

1. (86 + 7.3) − (43 + 6.33) = _____

2. (___ + ___) − (___ + ___) = _____

3. (___ + ___) − (___ + ___) = _____

4. (___ + ___) − (___ + ___) = _____

5. (___ + ___) − (___ + ___) = _____

6. (___ + ___) − (___ + ___) = _____

ANSWER BOX

24.37	4.9	43.97
39.19	43.06	8.33
34.67	9.17	10.27

Math Practice Puzzles: Fractions and Decimals © Bob Olenych, Scholastic Teaching Resources

Name _____ Date _____

Equal Values

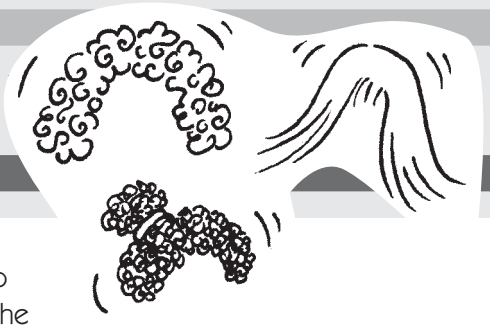

Solve the problems in both sets of boxes. Then match each answer in the top boxes to an equivalent answer in the bottom boxes. Discover the answer to the question by writing each word from the top set of boxes in the box below with the matching answer.

What kind of hair styles would invisible people have?

QUITE 4.340 + .672 = 5.012	**BUT** .749 − .109 =	**AT** 37.42 + 7.008 =	**NOT** 5.8 + 7.23 + 4.47 =
TO 34.77 − 24.89 =	**THEY** 24.36 + 9.042 =	**SURE** 14.008 − 6.094 =	**I'M** 16.2 + 8.77 + 5 =
I'M 256.8 − 47.7 =	**MUCH** 34.82 + 17.5 + 3.2 =	**THAT** 46.34 − 7.88 =	**EXACTLY** .834 + 17.608 =
BE 4.02 + 7.8 + 23.8 =	**WOULDN'T** 94.05 − 36.23 =	**CERTAIN** 4.05 + 3.82 + 1.25 =	**LOOK** 4.391 − 2.477 =
44.95 − 14.98 =	26.8 − 9.3 =	34.008 − 15.566 =	6.507 + 1.407 =
.456 + .184 =	145.6 + 63.5 =	8.446 − 3.434 = 5.012 **QUITE**	24.09 − 14.97 =
19.04 + 2.2 + 17.22 =	48.751 − 15.349 =	4.94 + 52.88 =	40.84 − 5.22 =
60.93 − 5.41 =	6.04 + 3.84 =	.56 + .008 + 1.346 =	56.609 − 12.181 =

Math Practice Puzzles: Fractions and Decimals © Bob Olenych, Scholastic Teaching Resources

Name _____ Date _____

Cross-Number Puzzle

Solve each of the multiplication problems carefully and write your answers in the correct across or down spaces in the cross-number puzzle. Each decimal point should be placed in the appropriate mini-box.

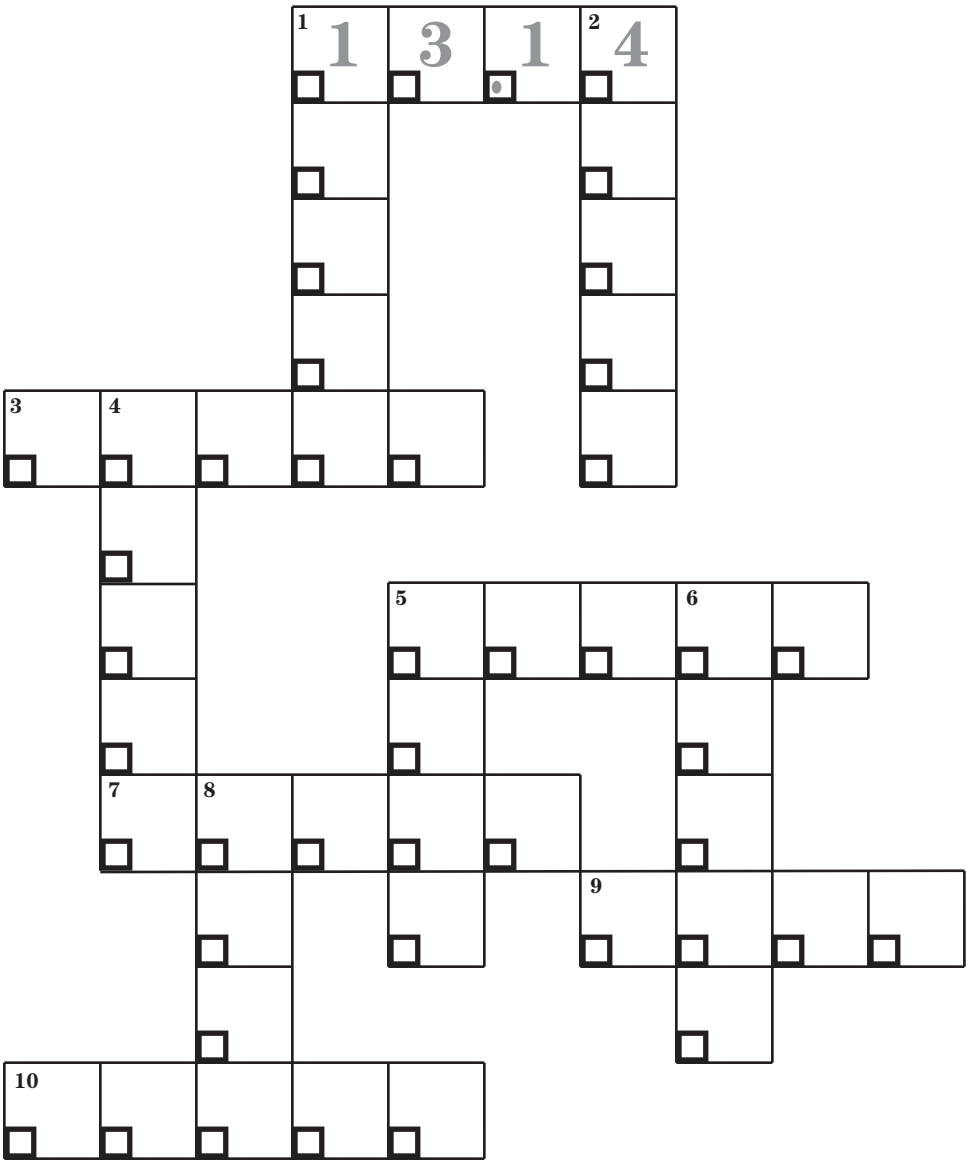

ACROSS

1. 4.38 × 3 = 13.14

3. 4377 × 0.5

5. 6931 × 0.5

7. 9.436 × 7

9. 369 × 2.2

10. 56.06 × 6

DOWN

1. 458 × 0.41

2. 6.41 × 72

4. 39.72 × 3

5. 38.4 × 9

6. 857 × 6.7

8. 7.34 × 9

Math Practice Puzzles: Fractions and Decimals © Bob Olenych, Scholastic Teaching Resources

Name _____ Date _____

Question and Answer

Solve all of the problems in the top set of boxes. Each answer in the top boxes matches an answer in the bottom boxes. Discover the question and answer by writing each word from the top set of boxes in the box below with the matching answer.

MAKE 5.78 x 4.3 24.854	**KNOW** 23.7 x 6.9	**THESE** 94.26 x 0.3	**THRIFTY** 55.55 x 0.5
MEET 47.3 x 0.26	**BOTH** 8.43 x 4.6	**HOW** 3.009 x 8	**CONTORTIONISTS** 76.3 x 63
TO 83.7 x 7.7	**CERTAINLY** 6.38 x 4.9	**LIKE** 5.22 x 7.3	**ENDS** 600 x 4.8
PEOPLE 96.4 x 3.9	**HOW** 83.5 x 68	**PEOPLE** 60.9 x 5.9	**ARE** 58.31 x 4.2

24.072	244.902	4,806.9	38.106
27.775	359.31 ?	28.278	375.96
31.262	163.53	5,678	644.49
Make 24.854	38.778	2880	12.298 !

Math Practice Puzzles: Fractions and Decimals © Bob Olenych, Scholastic Teaching Resources

Name _____ Date _____

Last Number–First Number

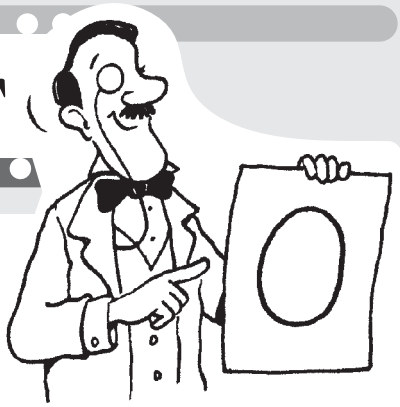

Solve the following multiplication problems. Write your answers in the winding puzzle below. Note: The last digit of each answer becomes the first digit of the next answer. Remember to include the decimal in the appropriate mini-box. Be sure to follow the arrows as you fill in the boxes, because you will have to write the following answers backward: 5, 6, 7, 8, 11, and 12. Then, use the numbers you've written in the shaded boxes to place the letters in the code at the bottom and answer this question:

Name the fictional Englishman who discovered the circle.

1. 5.63 × 2.4 = 13.512

2. 43.7 × 5.8

3. 7.68 × 82

4. .671 × 94

5. 6.37 × 7.5

6. 96.9 × 5.4

7. 78.1 × .83

8. 94.2 × 3.7

9. 4.83 × 93

10. 98.4 × .97

11. 9.73 × 86

12. 87.7 × 9.4

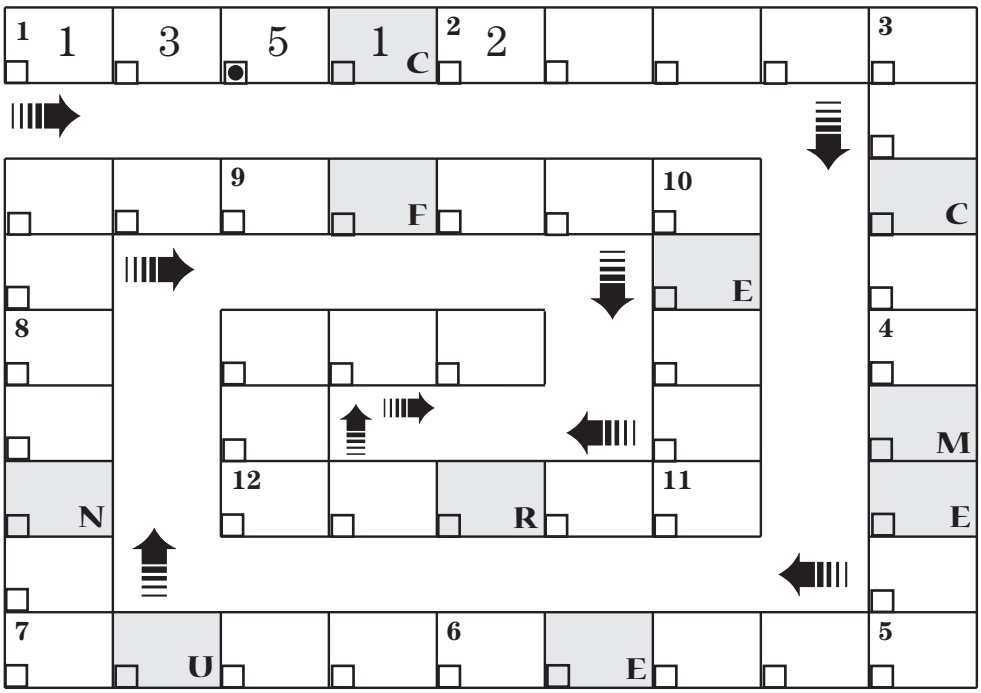

Sir

1	2	3	4	5	6	7	8	9	0

Math Practice Puzzles: Fractions and Decimals © Bob Olenych, Scholastic Teaching Resources

Name _____ Date _____

Crack the Code #2

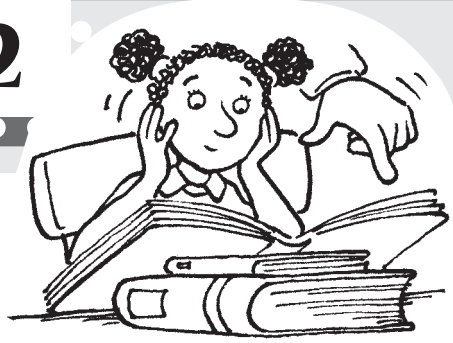

Complete each of the multiplication problems carefully. Write each letter from the top boxes in the box below with the matching answer. The shaded and unshaded areas make up the words that answer this riddle:

When the little girl's father encouraged her to study so she could get ahead, what did she say?

I .36 3.6 x 0.1	**D** 10 x 74.4	**A** 0.001 x 8.6	**E** 0.56 x 100	**A** 47 x 0.001
D 1,000 x 84	**R** 4.32 x 0.01	**D** 7.41 x 0.001	**U** 0.1 x 0.1	**A** 16.3 x 0.01
A 0.001 x 0.428	**E** 7.53 x 10	**Y** 3.12 x 1,000	**H** 12,121 x 0.01	**A** 0.001 x 48
E 95.6 x 0.1	**Y** 100 x 4.624	**B** 392 x 0.01	**L** 7.91 x 0.01	**D** 38.42 x 100
T 10 x 54.63	**A** 24.8 x 0.01	**V** 0.001 x 0.005	**H** 7.72 x 0.1	**D** 9.732 x 10

3.92	**0.01**	**546.30**	**744.0**	**0.047**
84,000	**3,842.00**	**3,120.00**	**I** **0.36**	**0.163**
0.0791	**0.0432**	**9.56**	**0.248**	**97.320**
462.400	**0.772**	**0.000428**	**0.000005**	**56.00**
0.0086	**121.21**	**75.30**	**0.048**	**0.00741**

____ ____ ____ ____ ____ ____ ____ ____ , ____

____ ____ ____ ____ ____ ____ ____ ____ ____ ____ ____

____ ____ ____ ____ ____ !

Math Practice Puzzles: Fractions and Decimals © Bob Olenych, Scholastic Teaching Resources

Division

Name _____ Date _____

Tic-Tac-Toe #2

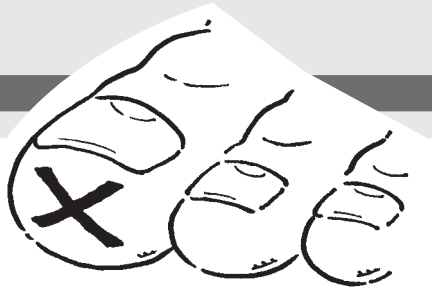

Complete all of the division problems. If your answer **does not have a remainder**, give that space an **X**, but if your answer does have a remainder, give it an **O**. Any three **X**s or **O**s in a straight line wins.

$7\overline{)43.75}$ = 6.25 X	$8\overline{)5.328}$	$4\overline{)376.7}$
$6\overline{)29.34}$	$6\overline{)20.09}$	$5\overline{)47.20}$
$8\overline{)17.85}$	$9\overline{)804.6}$	$7\overline{)237.3}$

Math Practice Puzzles: Fractions and Decimals © Bob Olenych, Scholastic Teaching Resources

Name _____ Date _____

Division Bingo

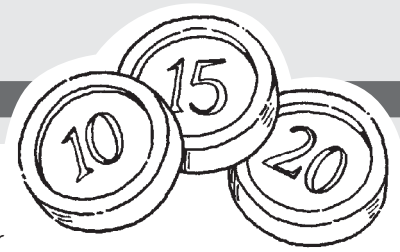

Solve the problems below and locate your answer in the bingo grid. Circle the answers you find in the grid. Any five answers in a line horizontally, vertically, or diagonally is a BINGO.

215.75 ÷ 2.5 **86.3**	334.64 ÷ 4.7	2.184 ÷ 0.56	1.7712 ÷ 4.8
44.148 ÷ 7.8	0.19414 ÷ 0.34	413.66 ÷ 4.3	591.79 ÷ 8.3
41.478 ÷ 0.93	24.948 ÷ 6.6	1.2738 ÷ 0.22	84.96 ÷ 1.2

B	I	N	G	O
71.2	6.38	5.55	3.78	71.82
4.9	96.2	4.35	5.79	.369
5.66	3.9	.571	86.3	7.67
81.6	77.7	4.363	71.3	5.94
44.6	3.934	2.8	70.8	76.72

Math Practice Puzzles: Fractions and Decimals © Bob Olenych, Scholastic Teaching Resources

Mixed Practice (addition, subtraction, multiplication, and division)

Name _____ Date _____

Decimal Fun

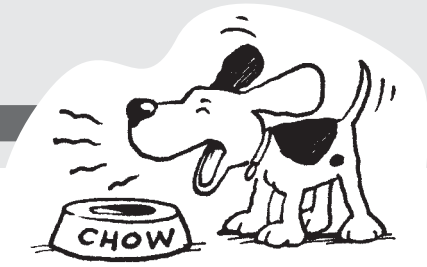

Solve each problem by working from left to right. When you finish a problem, locate the answer in a box below, then write the word above the answer.

Take 6.34	➜ **Add** 0.36	➜ **Multiply** by 34	➜ **Subtract** 4.02	=	223.78	= **STILL**
Take 37.2	➜ **Multiply** by 8.8	➜ **Subtract** 7.08	➜ **Add** 35.22	=		= **AND**
Take 84.55	➜ **Divide** by 5	➜ **Add** 6.81	➜ **Subtract** 4.63	=		= **SECOND**
Take 99.03	➜ **Subtract** 48.8	➜ **Multiply** by 9.6	➜ **Add** 42.7	=		= **WAS**
Take 0.945	➜ **Add** 99.45	➜ **Multiply** by 5	➜ **Subtract** 246	=		= **A**
Take 981.9	➜ **Divide** by 9	➜ **Add** 64.9	➜ **Multiply** by 3.3	=		= **YELPING**
Take 7.73	➜ **Multiply** by 9.6	➜ **Subtract** 71.008	➜ **Add** 94.7	=		= **THE**
Take 39.90	➜ **Subtract** 2.58	➜ **Multiply** by 6	➜ **Add** 34.2	=		= **WANTED**
Take 44.44	➜ **Add** 4.04	➜ **Multiply** by 4.4	➜ **Subtract** 4.004	=		= **PUPPY**
Take 9.06	➜ **Multiply** by 60.9	➜ **Add** 3.42	➜ **Subtract** 93.76	=		= **HUNGRY**

Why did the puppy start to bark after eating his dinner?

97.9	209.308	524.908	STILL 223.78	461.414
355.5	258.12	255.975	19.09	574.2

.

Math Practice Puzzles: Fractions and Decimals © Bob Olenych, Scholastic Teaching Resources

Name _____ Date _____

Follow the Arrows

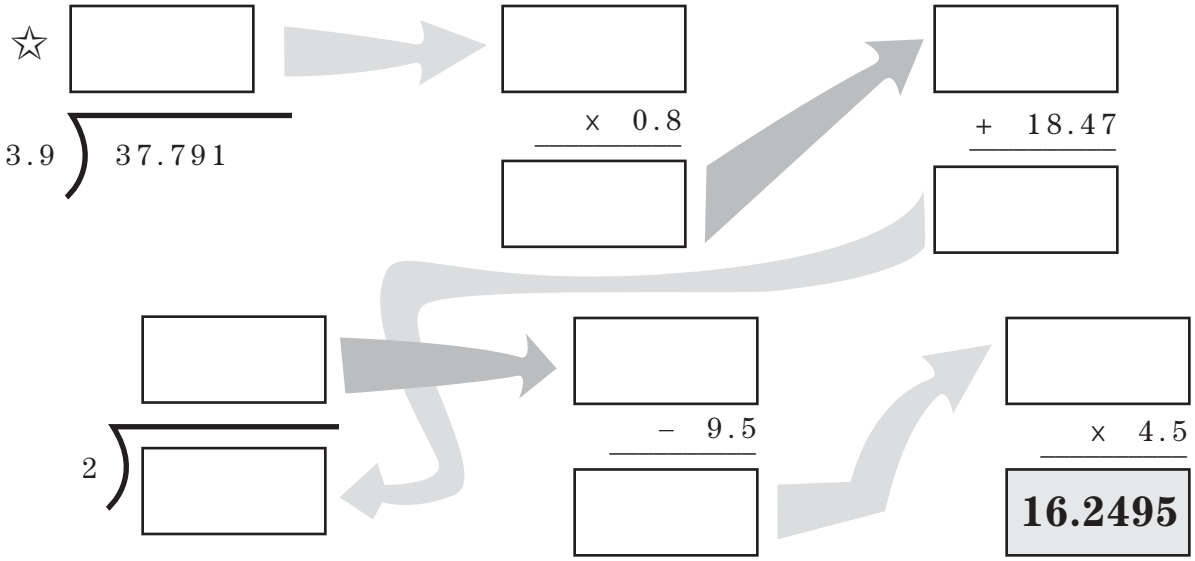

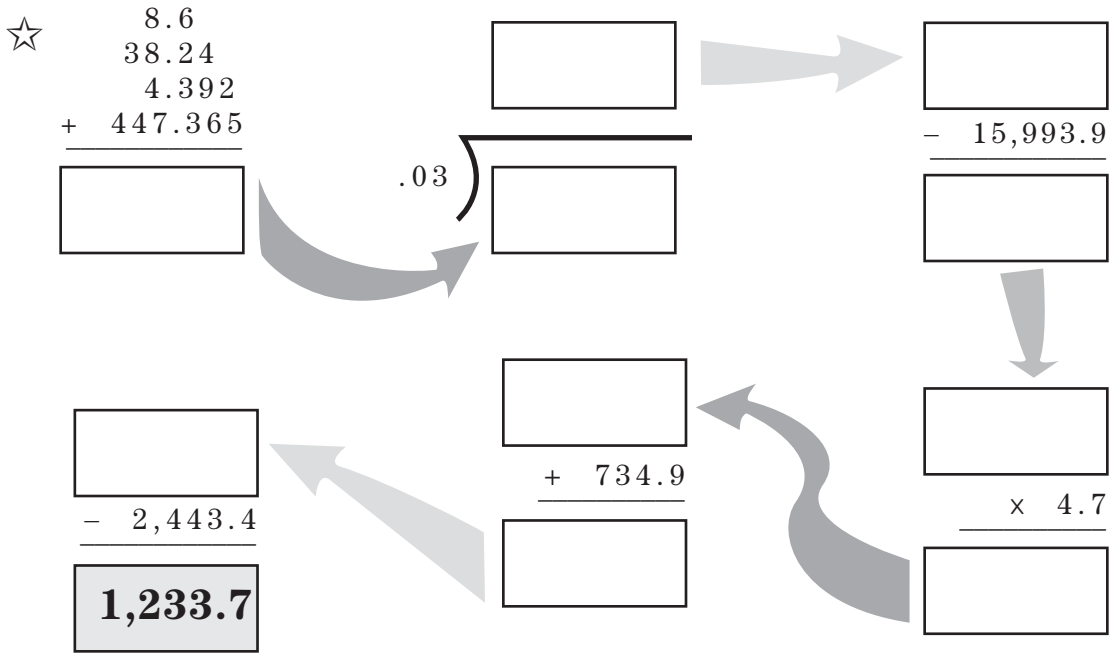

Begin at the ☆. Solve the division problem and write your answer in the box directly above the problem. Follow the arrow to the next box and copy your answer from the first box. Solve the next problem, follow the arrow, and copy your new answer in the next open box. Continue to solve the problems, copying each answer into the next box indicated by the arrow. When you've finished the puzzle correctly, your final answer should be the exact number needed to solve the final problem. Go on to the second puzzle and follow the same steps you used to work your way through the first one!

Math Practice Puzzles: Fractions and Decimals © Bob Olenych, Scholastic Teaching Resources

Mixed Practice (addition, subtraction, multiplication, and division)

Name _____ Date _____

Baseball Trivia

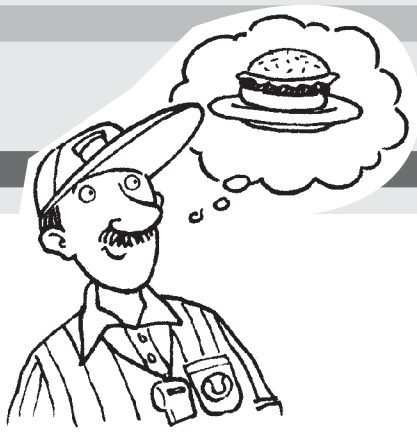

What do baseball umpires do before they eat?

Solve each of the problems carefully. Do the number problems first. Use these answers to help you solve the letter problems. When you finish a problem, locate the answer in the code boxes, then write the letter above the answer. If the answer appears in more than one box, fill in each box with the same letter.

O	4.9 x 7.1 = **34.79**	**L**	(4.8 ÷ 12) x 0.01 =
A	8.2 + 9.9 – 3.4 =	**E**	(**P** x **L**) + **A** =
H	**O** + **A** =	**R**	**H** + **L** – **P** =
P	22.04 – (2.3 x 7.8) =	**F**	**A** x **P** =
S	**E** – **A** =	**Y**	59.43 – 24.27 =
W	**F** – **O** =	**T**	**R** – (10 x 3.8) =
U	**Y** – **O** + **P** =	**B**	**O** – (**A** + **I**) =

I 4.6 + 14.4 =

7.394	49.49	14.7164	35.16

14.7	0.004	25.48	14.7	35.16	0.0164

1.09	45.394	4.47	0.0164	49.49

O		
34.79	60.27	60.27

7.394	49.49	14.7164	19	45.394

4.1	0.004	14.7	7.394	14.7164	0.0164

.

Math Practice Puzzles: Fractions and Decimals © Bob Olenych, Scholastic Teaching Resources

Name _____ Date _____

Decimal Match

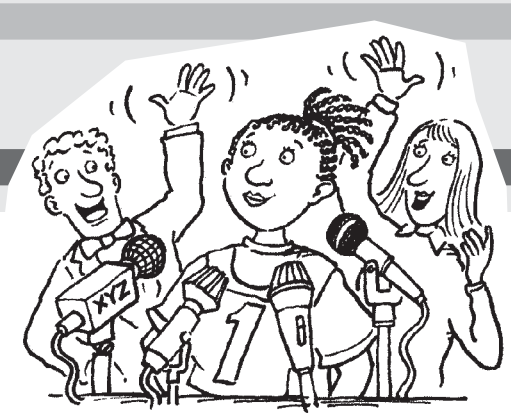

Write the answer to each decimal expression in the space provided. First write the answer as a fraction, and then as a decimal. Write the words from the problems in the matching answer spaces below to discover the punch line.

Why was the basketball player being congratulated?

1. Seven hundredths	= 7/100	= .07	= **THE**
2. Twelve and nine thousandths	=	=	= **A**
3. One hundred twelve and thirteen thousandths	=	=	= **HAD**
4. Seventeen and three tenths	=	=	= **MOTHER**
5. Seven thousandths	=	=	= **BOY**
6. Twenty-three and sixteen hundredths	=	=	= **JUST**
7. Four and four tenths	=	=	= **BOUNCING**
8. Seventeen and seventeen thousandths	=	=	= **PROUD**
9. Seven tenths	=	=	= **SHE**
10. Seventy-five and one hundredth	=	=	= **OF**
11. Seventeen and three thousandths	=	=	= **BABY**
12. One and nine hundredths	=	=	= **BECOME**

0.7	112.013	23.16	1.09
THE 0.07	17.017	17.3	75.01
12.009	4.4	17.003	0.007

.

Math Practice Puzzles: Fractions and Decimals © Bob Olenych, Scholastic Teaching Resources

Name _____ Date _____

Match It

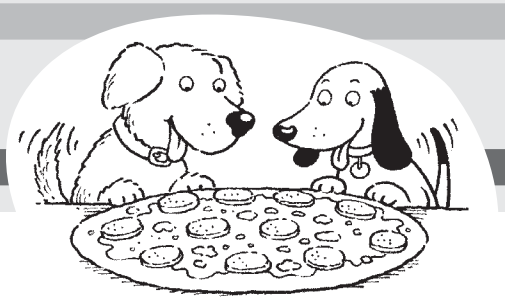

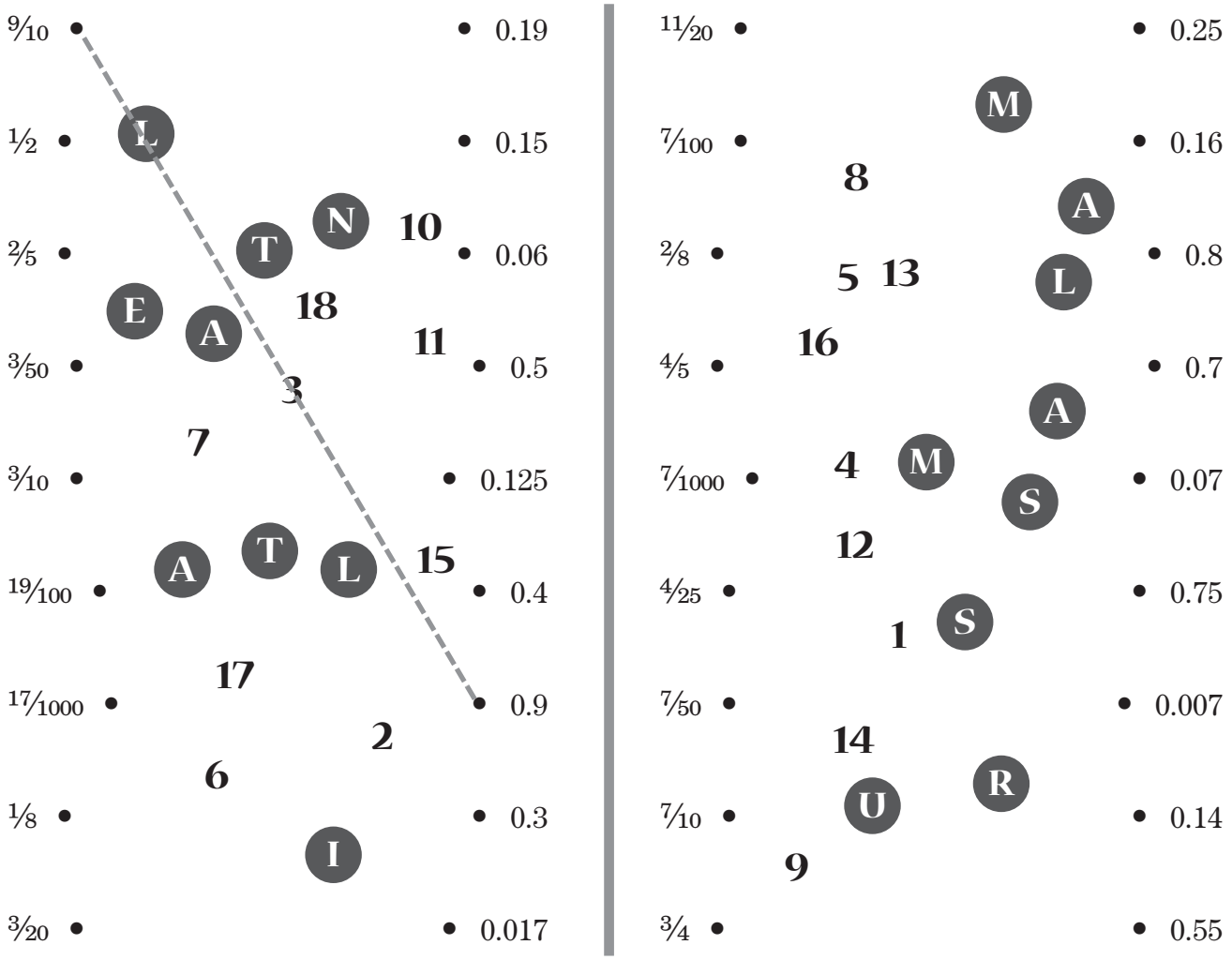

Solve the problems below by matching the fractions to the equivalent decimals. Use a ruler or a straightedge to draw a line from the question to the answer (dot to dot). Your line will pass through a number and a letter. The number tells you where to write your letter in the code boxes to find the answer to the riddle below.

What toppings do dogs like on their pizzas?

		L				'	'										
1	2	3	4	5	6		7	8	9	10	11	12	13	14	15	16	17	18

Math Practice Puzzles: Fractions and Decimals © Bob Olenych, Scholastic Teaching Resources

Name _____ Date _____

Super Challenge

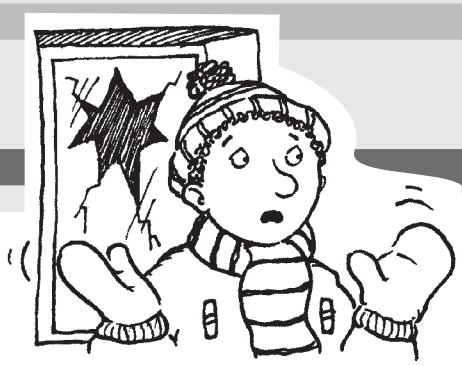

When Mr. Jones asked his sons who broke the window, what did one son say?

Solve each of the problems below. Then express each answer as a **decimal** in the space provided. Write the words from the problems in the matching answer spaces below to discover the punch line.

WHEN	=	$2\frac{1}{10} + 3\frac{3}{100} =$ **5.13**	**THREW**	=	$4\frac{9}{10} - 2\frac{3}{50} =$
HIM	=	$14\frac{83}{1000} - 14\frac{8}{100} =$	**IT**	=	$6\frac{4}{5} + \frac{4}{25} + \frac{7}{10} =$
THE	=	$\frac{4}{10} + \frac{4}{100} + \frac{4}{1000} =$	**AT**	=	$\frac{17}{1000} + 3\frac{19}{100} =$
I	=	$24\frac{4}{5} - 10\frac{1}{4} =$	**HE**	=	$4\frac{9}{10} - 2\frac{4}{5} =$
WAS	=	$\frac{3}{20} + \frac{2}{50} + \frac{5}{10} =$	**SNOWBALL**	=	$9\frac{12}{20} - 2\frac{7}{100} =$
DUCKED	=	$\frac{7}{10} + \frac{4}{5} + \frac{1}{2} =$	**JOEY**	=	$\frac{2}{4} + \frac{2}{5} + \frac{1}{2} =$

7.66	0.69	1.4	– 2.1	2.0	WHEN 5.13
14.55	2.84	0.444	7.53	3.207	0.003 .

Math Practice Puzzles: Fractions and Decimals © Bob Olenych, Scholastic Teaching Resources

ANSWER KEY

BREAK THE CODE (p. 7)

T = 7	E = 56	A = 12
R = 30	W = 6	H = 36
N = 16	O = 21	M = 15
I = 45	G = 10	K = 27
U = 20	Y = 25	S = 8

Why should you always read your work after using spell check?
Sew they're know miss steaks in you're righting.

EQUIVALENT FRACTION MATCH (p. 8)

1/4	2/5	3/8	1/3	4/6	1/5	1/2	7/9	1/8	2/3	3/5	7/10	3/4
5/8	4/10	18/32	3/9	14/24	7/35	8/8	15/18	3/10	6/9	6/10	10/30	6/8
6/8	8/6	6/12	21/27	12/18	3/15	1/2	9/8	4/24	8/12	18/18	3/6	9/12
3/6	6/10	7/9	15/18	1/3	6/10	6/8	6/9	1/3	18/18	6/9	14/20	1/2
3/12	5/20	12/32	4/12	6/8	5/25	7/13	11/33	2/8	4/8	12/20	1/2	6/12
7/28	15/18	18/48	6/18	8/12	4/20	8/8	14/18	4/32	10/15	6/10	15/30	3/3
3/12	6/15	6/16	8/8	3/9	8/8	7/14	33/33	2/16	6/9	1/6	35/50	7/14
5/20	4/10	9/16	8/8	12/12	6/30	10/20	8/8	3/24	16/24	8/9	42/42	6/8
6/24	10/30	15/40	12/27	12/30	6/35	3/6	3/3	6/48	6/9	6/30	3/4	6/8
4/16	6/20	6/24	8/8	9/12	4/16	6/10	24/27	5/40	10/24	30	21/28	5/20

What four letters did the crowd chant to the man who had been in the ring with the professional wrestler?
RUOK

EQUAL VALUES (p. 9)

1 1/3	1 1/2	1 1/6
1 5/6	1 3/5	1 3/4
1 2/5	1 4/9	2 1/2
2 1/5	1 2/7	1 1/4
1 2/3	1 1/8	2 3/4
1 3/7	1 1/12	1 1/5

When the teacher asked for a sentence containing the word "avenue," what did one student say?
My best friend's dog is about to have puppies and soon I'll avenue *golden retriever to play with.*

GREATER THAN (p. 10)

1/3	4/9	6/15	3/6
3/5	10/15	7/10	13/20
1/2	9/16	3/4	6/10
4/6	14/18	9/12	21/24
1/4	5/6	4/12	6/16
5/8	11/16	16/24	21/32

When the teacher asked for a sentence containing the word "climate," what did one student say?
When my group arrived at the base of the mountain it was so steep that we couldn't climate.

LEAST TO GREATEST (p. 11)

1/12	1/6	1/4	1/ 3	3/8	5/12
1/30	2/15	1/5	5/20	3/10	2/5
1/2	7/12	5/8	2/3	3/4	5/6
1/7	8/28	3/7	7/14	5/7	7/7
1/5	4/10	4/6	7/10	4/5	13/15
2/4	9/16	20/32	6/8	13/16	8/8

How many schoolbooks can be put into an empty backpack?
Only one because after that the bag is not empty.

WHAT DID THE OCEAN SAY TO THE SEASHORE? (p. 12)

1. 6	**7.** 10	**13.** 56
2. 15	**8.** 20	**14.** 30
3. 14	**9.** 40	**15.** 21
4. 12	**10.** 8	**16.** 63
5. 18	**11.** 24	**17.** 36
6. 28	**12.** 16	**18.** 9

Nothing—it just waved.

FIND THE MATCH (p. 13)

6/9 = 2/3	12/14 = 6/7
6/18 = 1/3	2/8 = 1/4
2/12 = 1/6	15/21 = 5/7
14/16 = 7/8	6/12 = 1/2
3/27 = 1/9	10/16 = 5/8
9/12 = 3/4	4/20 = 1/5
8/18 = 4/9	14/18 = 7/9
8/36 = 2/9	10/12 = 5/6
6/10 = 3/5	9/21 = 3/7
10/18 = 5/9	12/32 = 3/8

Why did the sword swallower swallow an umbrella?
He knew that he would be retiring very soon so he wanted to put something away for a rainy day.

DID YOU HEAR? RIDDLES (p. 14)

S = 6/7	K = 1/2	T = 7/8
Y = 1/3	I = 5/9	C = 2/5
A = 2/3	U = 7/9	M = 3/4
O = 1/4	E = 5/8	R = 4/9
P = 3/5	N = 1/12	H = 5/7
L = 5/12		D = 1/5

Did you hear…
. . . about the construction worker's shirt collar?
Never mind—*I don't like dirty stories.*
. . . about the woman who swallowed a fish bone?
Never mind—*It really chokes me up.*

STICKY CODE (p. 15)

R = 1/2	A = 5/6
I = 1	N = 2/3
G = 2/5	E = 3/4
O = 6/7	Y = 5/8
T = 7/9	K = 1/5
H = 5/7	S = 9/10
L = 1/8	C = 1/12
V = 8/9	W = 3/5

What did one bottle of glue say to the other?
We will certainly have to stick together.

MIXED NUMBER SEARCH (p. 16)

12 5/8	4 1/3	5 1/3	5 7/12
33 1/2	8 1/6	12 1/4	13 2/7
12 2/3	5 1/7	7 4/5	7 1/2
11 2/3	11 1/2	23 1/8	5 2/5

H 3	G 5	D ½	E 3	W 4	A 7/11	N 4	T ⅓
N 7	T 2	H 1	I 2	S 5/6	S 2	H 3	I 1/6
R 1	T 3	S 3/7	E 4	D 3	B 1	O 2	Y 3/5
T 3	O 9	B 9/10	S 3	A 3	M ½	E 7	A ⅓
H 5	I 7/12	V 3	S 5	T 3/5	E 2	A 8	R 1/6
R 2	Y 5	H 7	E 4/5	C 9	O 1	U 1	L 2/3
D 1	S 1	N ½	O 8	W 1	I 2	N ¼	O 7
L 6	C 4	R 5	E ⅓	A 3	T 3	E 7	D ½

Why did the cat sleep with the ceiling fan on?
He wanted to be a very cool cat.

WHY COULDN'T THE GREAT HOUDINI EVER ANSWER THE PHONE? (p. 17)

N = 11/12	L = 19/30
C = 1 1/9	E = 1 3/20
A = 1 1/3	D = 1 1/6
H = 1	W = 3/5
Y = 1 2/15	T = 4/5
U = 1 1/4	M = 13/18
I = 5/6	P = 13/14
G = 1 1/15	S = 9/10

The magician was always tied up.

Math Practice Puzzles: Fractions and Decimals © Bob Olenych, Scholastic Teaching Resources

LOW-GRADE INFECTION (p. 18)

11/24	1/3	1/10	5/24
1/6	7/18	1/4	4/15
1/12	1/2	1/8	1/36
3/10	2/15	5/12	4/9

Why did the boy's dad suffer from a low-grade infection?
Every time he saw his son's school report card he always felt sick to his stomach.

HUMPTY DUMPTY RIDDLE (p. 19)

G = 2 1/4	**A** = 8 3/10	**P** = 4 7/9
F = 4 7/12	**I** = 5 3/4	**N** = 5 5/12
U = 6 1/30	**E** = 1 1/2	**K** = 7 4/15
T = 3 7/10	**R** = 4 17/24	**M** = 4 1/12
O = 9 5/12	**L** = 1 2/9	**B** = 6 5/12

Why did Humpty Dumpty have a great fall?
To make up for a boring fall.

WHAT'S HIS REASON? (p. 20)

A = 5	**R** = 12	**O** = 6
S = 8	**D** = 11	**T** = 19
P = 4	**C** = 9	**U** = 21
B = 15	**H** = 17	**Y** = 14
V = 13	**I** = 7	**L** = 23
E = 10		**W** = 18

Why did the preschooler take his toy car to school?
The little boy's purpose was to drive his teacher up the wall.

LET'S FLY SOUTH (p. 21)

U = 2 1/3	**G** = 4 5/9	**H** = 1 1/4
E = 3 1/2	**C** = 8 1/2	**W** = 3 1/6
O = 4 1/4	**N** = 3 13/20	**D** = 2 1/2
M = 5 5/7	**I** = 6 3/5	**L** = 2 9/14
T = 3 7/12	**A** = 7 7/10	**K** = 4 2/3

Why do birds fly south for the winter?
It would take them much too long to walk.

39 ERRORS (p. 22)

x	1/2	4	1/9	1/5	1/7	8	3	1/6	1/3	9	5	1/4	2	1/10
1/4	1/8	1/4	1/36	1/20	1/28	1/4	3/4	1/24	1/16 **1/12**	4/9 **9/4**	4/5 **5/4**	1/16	2/4	1/40
1/3	1/6	4/3	1/27	1/15	3/7 **1/21**	8/3	1/9 **3/3**	1/18	1/12 **1/9**	9/3	5/3	1/12	2/3	1/30
1/8	1/15 **1/16**	8/4 **4/8**	1/64 **1/72**	1/40	8/7 **1/56**	8/8	1/24 **3/8**	1/48	1/21 **1/24**	8/9 **9/8**	5/8	4/8 **1/32**	8/2 **2/8**	10/8 **1/80**
1/2	1 **1/4**	4/2	3/9 **1/18**	1/10	2/7 **1/14**	8/2	1/6 **3/2**	1/12	1/4 **1/6**	9/2	5/2	3/4 **1/8**	2/2	1/20
1/6	1/3 **1/12**	6/4 **4/6**	1/48 **1/54**	1/30	1/28 **1/42**	8/6	1/18 **3/6**	1/36	1/9 **1/18**	9/6	5/6	4/6 **1/24**	6/2 **2/6**	1/60
1/3	1/7 **1/10**	5/4 **4/5**	1/45	1/25	1/30 **1/35**	5/8 **8/5**	1/15 **3/5**	1/30	1/15	9/5	5/5	4/5 **1/20**	2/5	1/50
7	2/7 **7/2**	28	9/7 **7/9**	7/5	7/7	56	21	7/6	7/3	63	35	4/7 **7/4**	14	7/10

What did the poodle say when it sat on some sandpaper?
RUFF

CROSS THEM OUT (p. 23)

7 4/5	5 3/5	7 3/5	4 7/8
12	28 1/3	16	12 3/4
7 1/3	9 4/5	10 1/2	12 1/2
52	6 3/5	10 2/3	3 3/4

What happens to a rabbit when it gets very angry?
The bunny really gets hoppin' mad.

GONE FISHING (p. 24)

E = 1 1/2	**D** = 2/3	**B** = 1
S = 5	**F** = 2	**O** = 7 1/2
N = 1 1/5	**H** = 1 3/7	**I** = 1 2/3
T = 3/8	**M** = 15	**A** = 1/8
W = 3 1/2	**R** = 1 4/5	**L** = 3 1/3

Why couldn't Batman go bass fishing?
His little friend robin ate all the worms.

TIC–TAC–TOE #1 (p. 25)

3 5/7 O	1 3/28 O	3 X
2 X	3 X	1 3/14 O
1 3/7 O	2 1/12 O	1 7/8 O

SURFER BOY (p. 28)

Y 1109.87	**E** 93.394	**I** 4.217
A 1.846	**R** 305.99	**L** 151.643
W 404.127	**P** 14.46	**G** 165.60
N 5.195	**M** 67.897	**S** 116.5
O 360.039	**D** 932.255	**H** 79.901
T 204.89		

Why did the surfer boy hurry across the busy street?
He simply wanted to get to the other tide.

CRACK THE CODE #1 (p. 29)

68.105	35.214	151.30	813.032
767.479	560.02	31.81	156.538
42.846	82.628	507.94	65.856

What bad news did the ringmaster at the circus convey to the audience?
We must apologize but the invisible man won't be seen here tonight.

LET'S PLAY BINGO (p. 30)

13.006	3.606	1.9	1.77	15.88
14.2	54.25	11.263	3.67	85.5
12.445	2.17	53.5	90.8	10.5

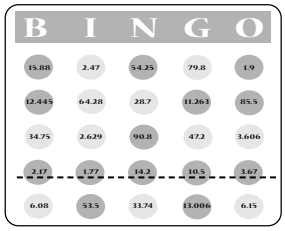

WHAT'S THE DIFFERENCE? (p. 31)

197.33	361.657	898.106	797.55
351.17	2.845	77.79	642.7
9.959	405.16	884.48	15.055

What's the difference between school teachers and train engineers?
School teachers train the mind while the train engineers mind the train.

Math Practice Puzzles: Fractions and Decimals © Bob Olenych, Scholastic Teaching Resources

SHAPELY MATH (p. 32)

1. (86 + 7.3) − (43 + 6.33) = 43.97
2. (2.72 + 3.64) − (2.4 + 4.07) = 24.37
3. (64.1 + 2.46) − (3.07 + 24.3) = 39.19
4. (.83 + 14.9) − (2.4 + 3.06) = 10.27
5. (5.5 + 6.1) − (3.64 + 3.06) = 4.9
6. (64.1 + 3.07) − (14.9 + 1.76) = 34.67

EQUAL VALUES (p. 33)

5.012	.640	44.428	17.5
9.88	33.402	7.914	29.97
209.1	55.52	38.46	18.442
35.62	57.82	9.12	1.914
29.97	17.5	18.442	7.914
0.64	209.1	5.012	9.12
38.46	33.42	57.82	35.62
55.52	9.88	1.914	44.428

What kind of hair styles would invisible people have?
I'm not exactly sure but I'm quite certain that they wouldn't be much to look at.

CROSS-NUMBER PUZZLE (p. 34)

ACROSS: 1. 13.14 **3.** 2188.5 **5.** 3465.5 **7.** 66.052 **9.** 811.8 **10.** 336.36

DOWN: 1. 187.78 **2.** 461.52 **4.** 119.16 **5.** 345.6 **6.** 5741.9 **8.** 66.06

QUESTION AND ANSWER (p. 35)

24.854	163.53	28.278	27.775
12.298	38.778	24.072	4806.9
644.49	31.262	38.106	2880
375.96	5,678	359.31	244.902

How are contortionists like thrifty people?
These people certainly know how to make both ends meet!

LAST NUMBER—FIRST NUMBER (p. 36)

1. 13.512	**2.** 253.46	**3.** 629.76
4. 63.074	**5.** 47.775	**6.** 523.26
7. 64.823	**8.** 348.54	**9.** 449.19
10. 95.448	**11.** 836.78	**12.** 824.38

Name the fictional Englishman who discovered the circle.
Sir Cumference

CRACK THE CODE #2 (p. 37)

I = 0.36	**D** = 744.0
A = 0.0086	**E** = 56.00
A = 0.047	**D** = 84,000
R = 0.0432	**D** = 0.00741
U = 0.01	**A** = 0.163
A = 0.000428	**E** = 75.30
Y = 3,120.00	**H** = 121.21
A = 0.048	**E** = 9.56
Y = 462.400	**B** = 3.92
L = 0.0791	**D** = 3,842.00
T = 546.30	**A** = 0.248
V = 0.000005	**H** = 0.772
D = 97.320	

When the little girl's father encouraged her to study so she could get ahead, what did she say?
But daddy, I already have a head!

TIC-TAC-TOE #2 (p. 38)

6.25 X	.666 X	94.175 O
4.89 X	3.348 O	9.44 X
2.23125 O	89.4 X	33.9 X

DIVISION BINGO (p. 39)

86.3	71.2	3.9	.369
5.66	.571	96.2	71.3
44.6	3.78	5.79	70.8

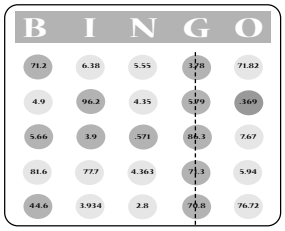

DECIMAL FUN (p. 40)

223.78 355.5 19.09 524.908
255.975 574.2 97.9 258.12
209.308 461.414

Why did the puppy start to bark after eating his dinner?
The puppy was still hungry and wanted a second yelping.

FOLLOW THE ARROWS (p. 41)

9.69 ➜ 7.752 ➜ 26.222 ➜ 13.111➜ 3.611
498.597 ➜ 16619.9 ➜ 626.0 ➜ 2942.2 ➜ 3677.1

BASEBALL TRIVIA (p. 42)

O = 34.79	**L** = 0.004
A = 14.7	**E** = 14.7164
H = 49.49	**R** = 45.394
P = 4.1	**F** = 60.27
S = 0.0164	**Y** = 35.16
W = 25.48	**T** = 7.394
U = 4.47	**B** = 1.09
	I = 19

What do baseball umpires do before they eat?
They always brush off their plates.

DECIMAL MATCH (p. 43)

1. 7/100 = 0.07 **2.** 12 9/1000 = 12.009
3. 112 13/1000 = 112.013
4. 17 3/10 = 17.3 **5.** 7/1000 = 0.007
6. 23 16/100 = 23.16 **7.** 4 4/10 = 4.4
8. 17 17/1000 = 17.017
9. 7/10 = 0.7 **10.** 75 1/100 = 75.01
11. 17 3/1000 = 17.003
12. 1 9/100 = 1.09

Why was the basketball player being congratulated?
She had just become the proud mother of a bouncing baby boy.

MATCH IT (p. 44)

1. 0.9 **2.** 0.5 **3.** 0.4 **4.** 0.06 **5.** 0.3 **6.** 0.19 **7.** 0.017 **8.** 0.125 **9.** 0.15 **10.** 0.55 **11.** 0.07 **12.** 0.250 **13.** 0.8 **14.** 0.007 **15.** 0.16 **16.** 0.14 **17.** 0.7 **18.** 0.75

What toppings do dogs like on their pizzas?
Salami 'n' muttsarella

SUPER CHALLENGE (p. 45)

First column: 5.13, 0.003, 0.444 14.55, 0.69, 2.0
Second column: 2.84, 7.66, 3.207 2.1, 7.53, 1.4
When Mr. Jones asked his sons who broke the window, what did one son say?
It was Joey—he ducked when I threw the snowball at him.

Math Practice Puzzles: Fractions and Decimals © Bob Olenych, Scholastic Teaching Resources