HCF & LCM Venn Diagrams

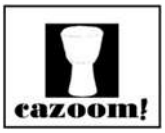

Section A

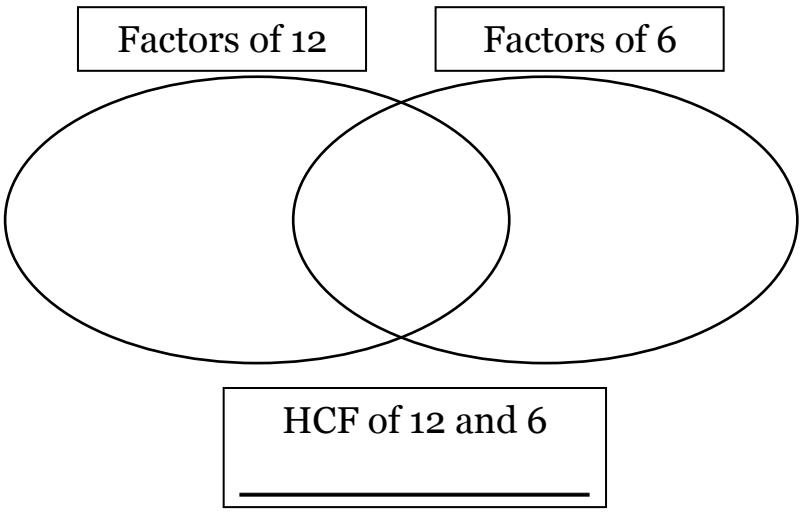

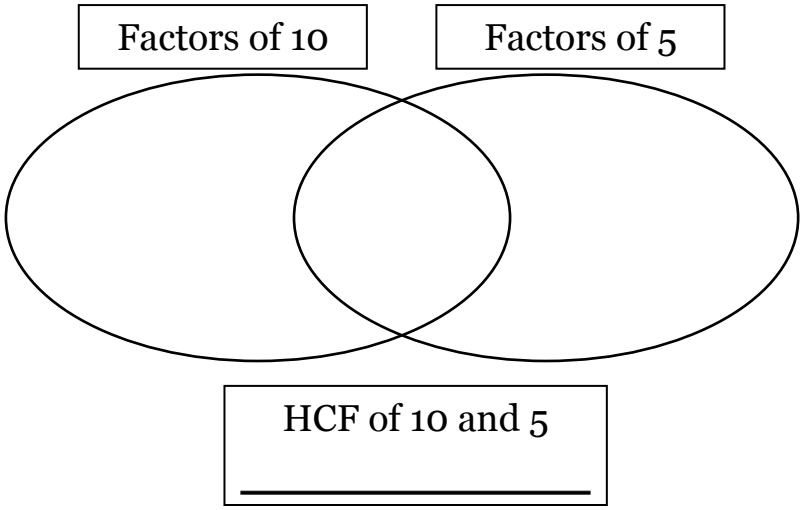

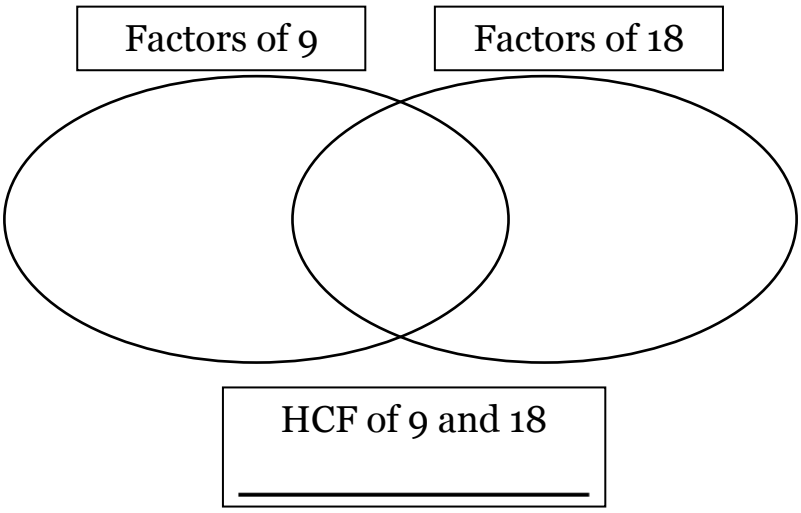

©cazoom one to one resources
www.chamberstuition.co.uk

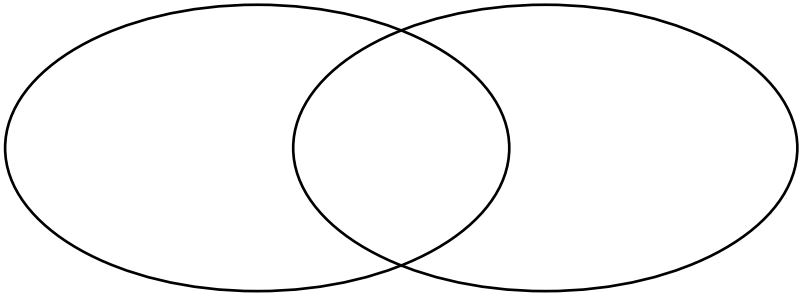

Factors of 12

Factors of 16

HCF of 12 and 16

_____

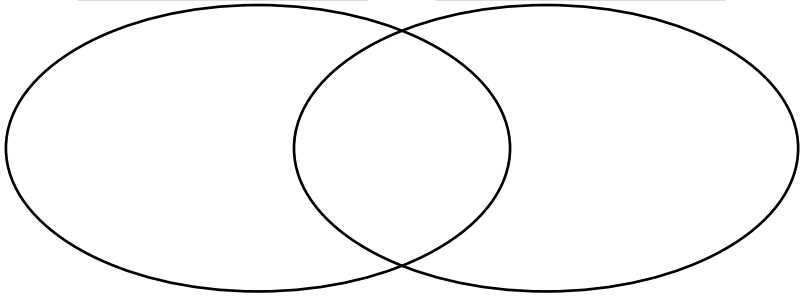

Factors of 15

Factors of 20

HCF of 15 and 20

_____

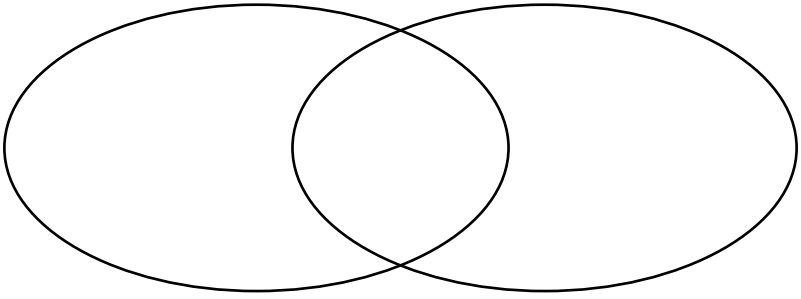

Factors of 18

Factors of 24

HCF of 18 and 24

_____

©cazoom one to one resources
www.chamberstuition.co.uk

Section B

First 10 multiples of 4

First 10 multiples of 6

Common multiples of 4 and 6

LCM of 4 and 6

First 10 multiples of 2

First 10 multiples of 5

Common multiples of 2 and 5

LCM of 2 and 5

First 10 multiples of 5

First 10 multiples of 8

Common multiples of 5 and 8

LCM of 5 and 8

©cazoom one to one resources
www.chamberstuition.co.uk

First 10 multiples of 8

First 10 multiples of 12

Common multiples of 8 and 12	LCM of 8 and 12
_____	_____

First 10 multiples of 50

First 10 multiples of 20

Common multiples of 50 and 20	LCM of 20 and 50
_____	_____

Section C

1] Find the HCF of 15 and 30
2] Find the LCM of 15 and 30
3] Find the HCF of 15 and 20
2] Find the LCM of 15 and 20
4] Find the HCF of 13 and 26
5] Find the LCM of 13 and 26
6] Find the HCF of 250 and 200
7] Find the LCM of 250 and 200
8] Find the HCF of 100 and 220

©cazoom one to one resources
www.chamberstuition.co.uk