2 For each pair of shapes shade or colour the second shape to match the fraction shown.

(**a**)

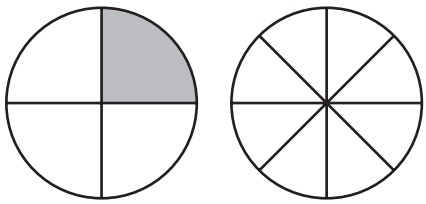

(**b**)

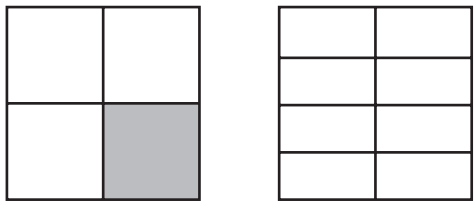

(**c**)

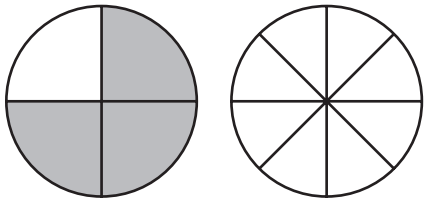

(**d**)

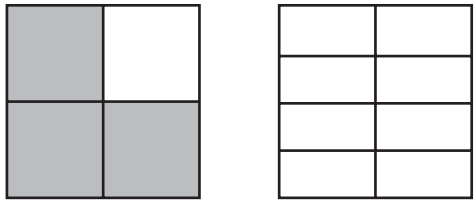

(**e**)

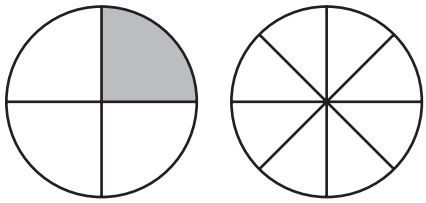

(**f**)

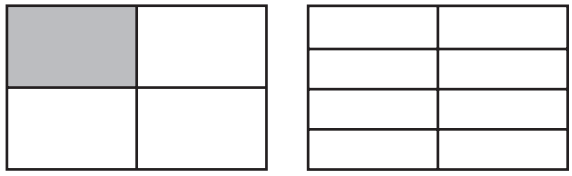

(**g**)

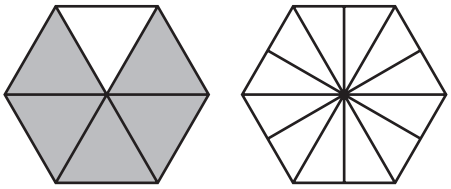

(**h**)

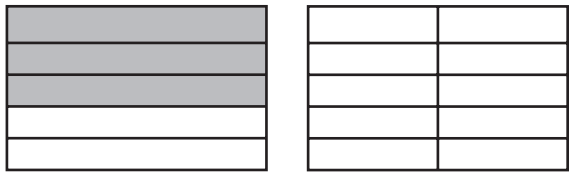

(**i**)

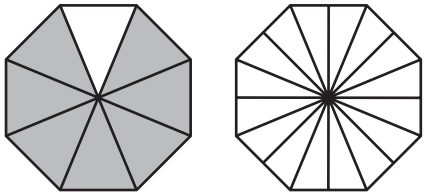

(**j**)

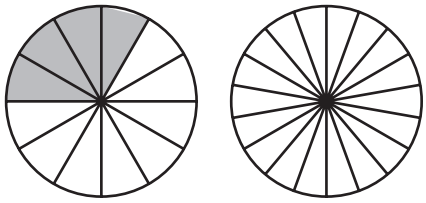

3 Write the fraction that you have shaded next to each shape.

© Heinemann Education 2005, Scottish Secondary Mathematics, S2 Teacher's Resource File